BARIADI HIGH SCHOOL
Geography Department

Photograph Interpretation

SAMPLE QUESTIONS

2020

Pius

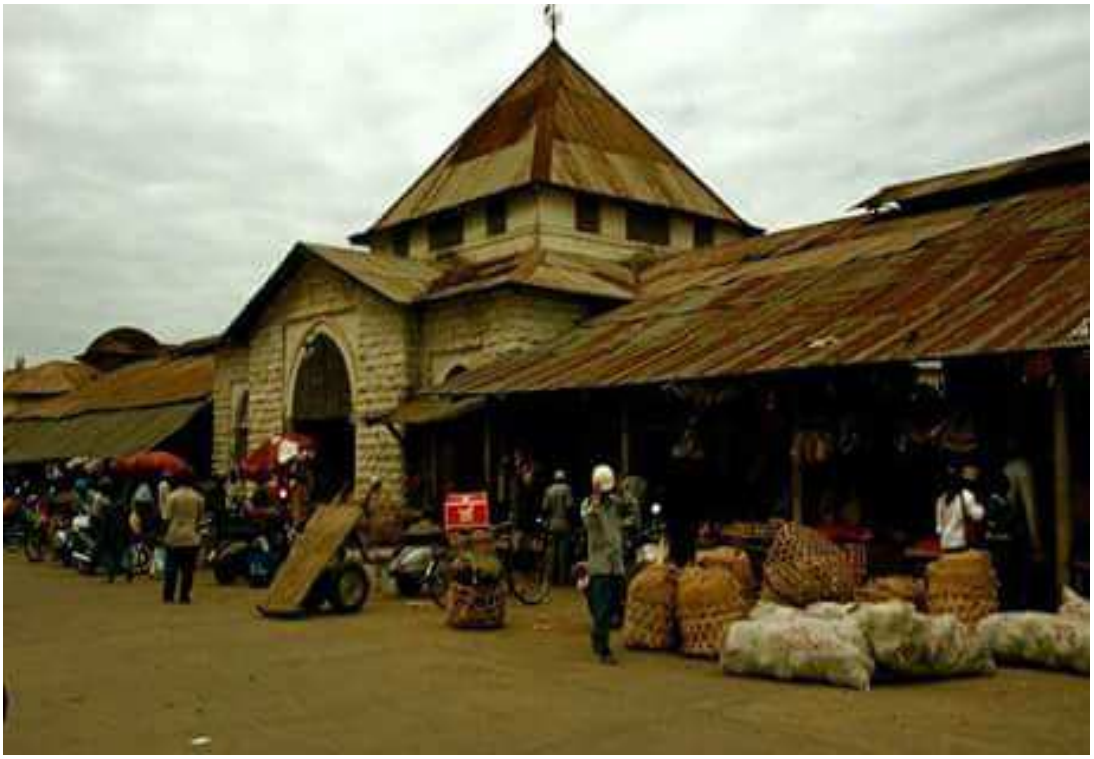

a) With two reasons what is the type of photograph shown above?

b) What is the activity shown in the photograph?

c) What are the threeimportance of those activities?

d) That place is importance for other sectors what are those?

e) Give any three problems that may face such place.

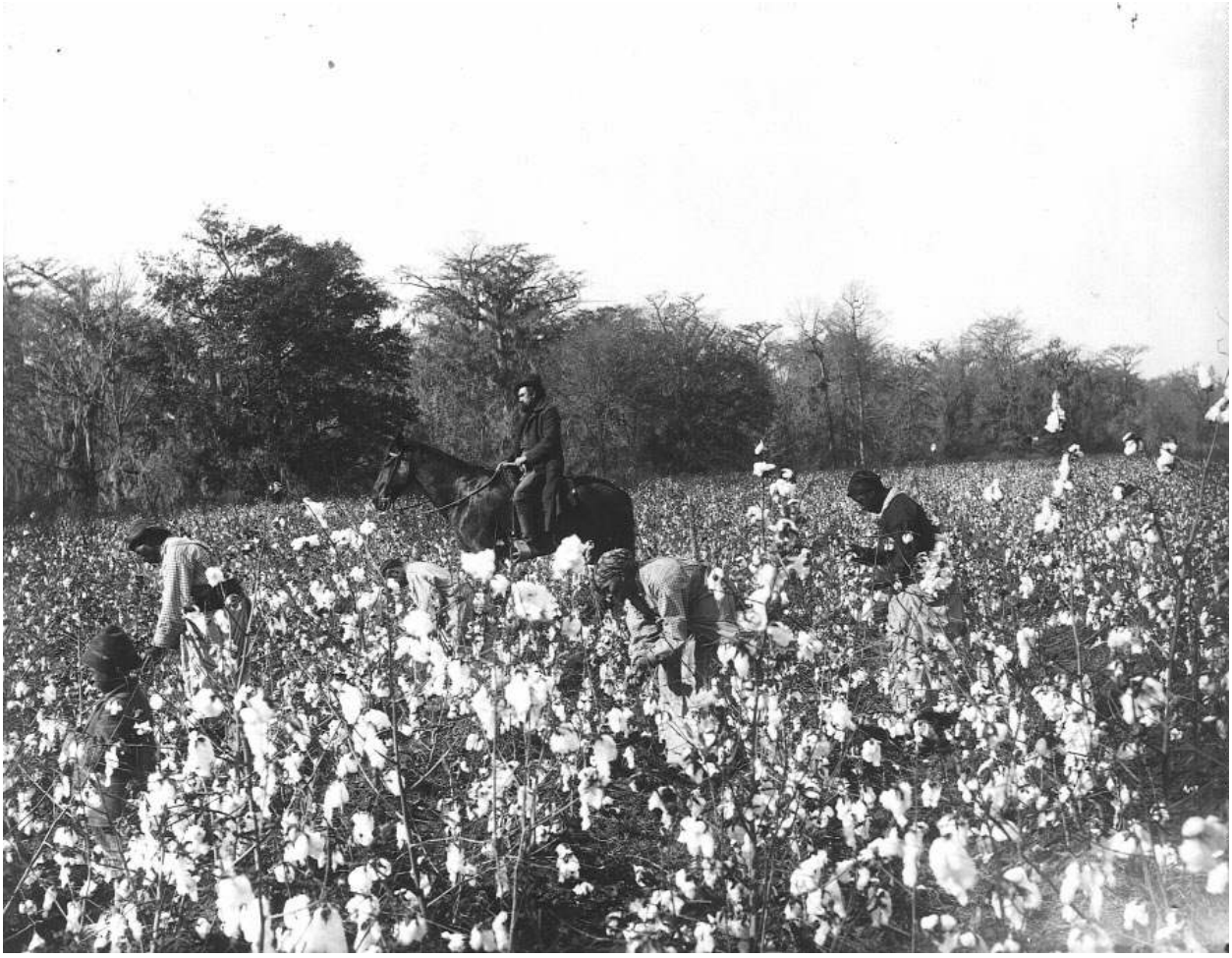

a) With strong two reasons what is the type of photograph shown above?

b) What is the activity done by those people?

c) Apart from agricultural sector what are the other sectors can be improved by that product?

d) What are the conditions necessary for the growing those product?

E) In Tanzania in which regions are famous in producing that Shown above?

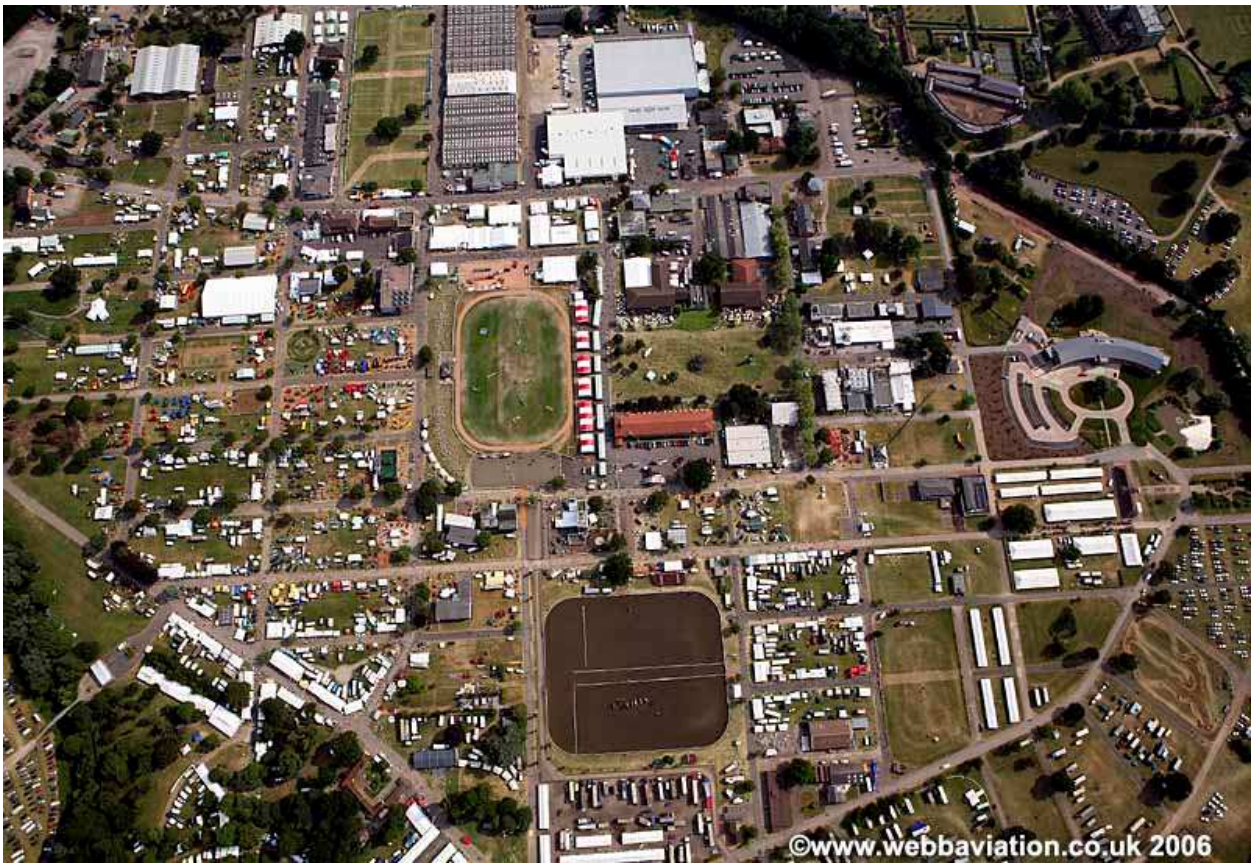

a) With two reasons what is the type of photograph shown above?

b) Briefly explain the types of settlement that can found in above place.

c) What is the function of that place?

d) What are the two environmental problems that can be arise in that place?

e) There areseveral reasons which make that place to be like it are what those reasons? Give any three.

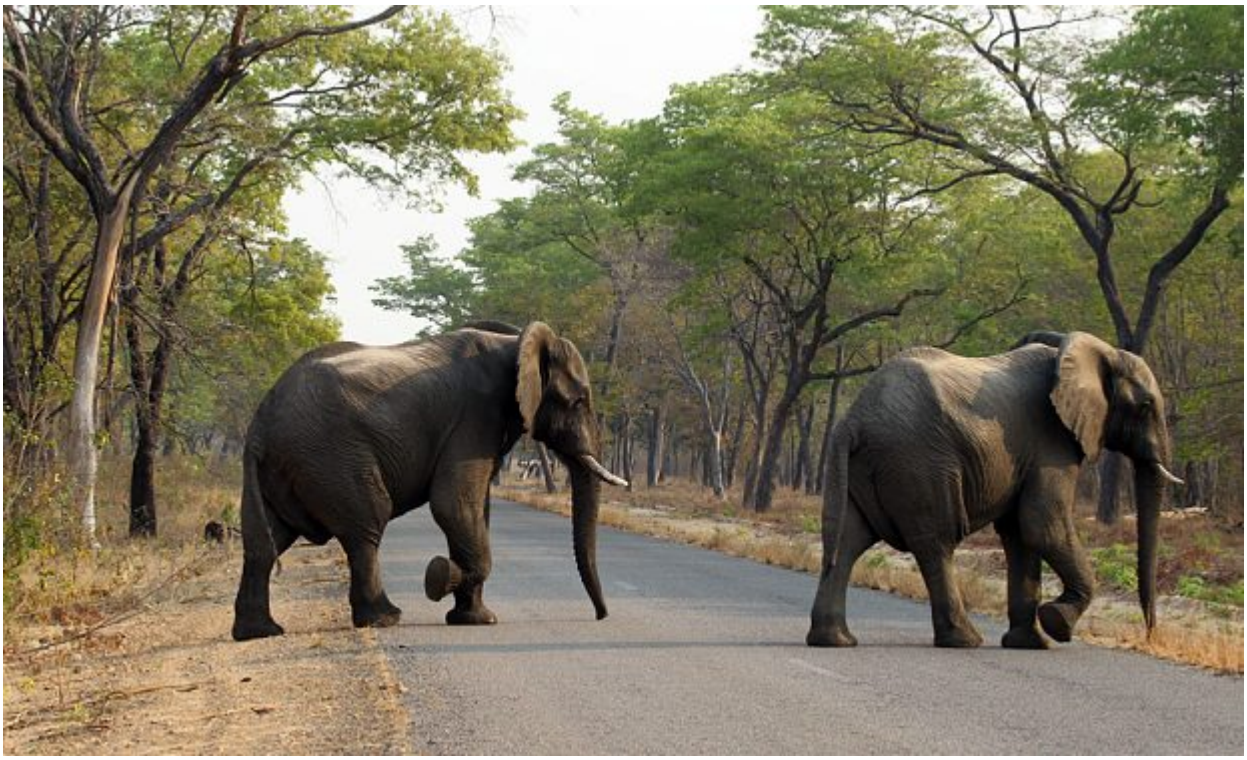

a) With the reasons what is the type of photograph shown above?

b) What is the function of that place?

c) Give three challenges and three remedies for above animals.

d) In your opinion there are any reasons to protect such animals? If there give any four reasons and if not give the same.

e) In Tanzania where you can find the place like that?

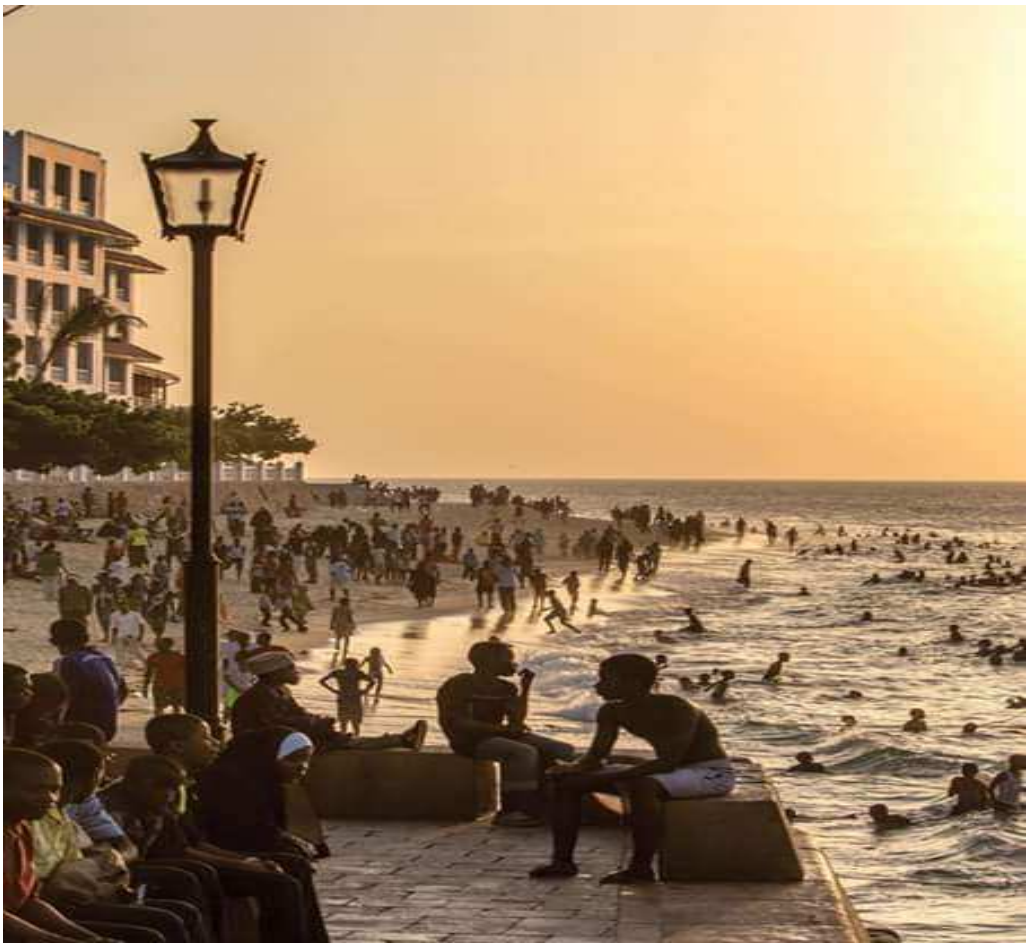

a) With reasons what are the type of photograph shown above?

b) Do you think at what time that photograph was taken why?

c) Whatis the importance’ s of such place above?

d) Mention any four problems may be faces such place? Give any three.

e) What are the steps must be done to improve such place?

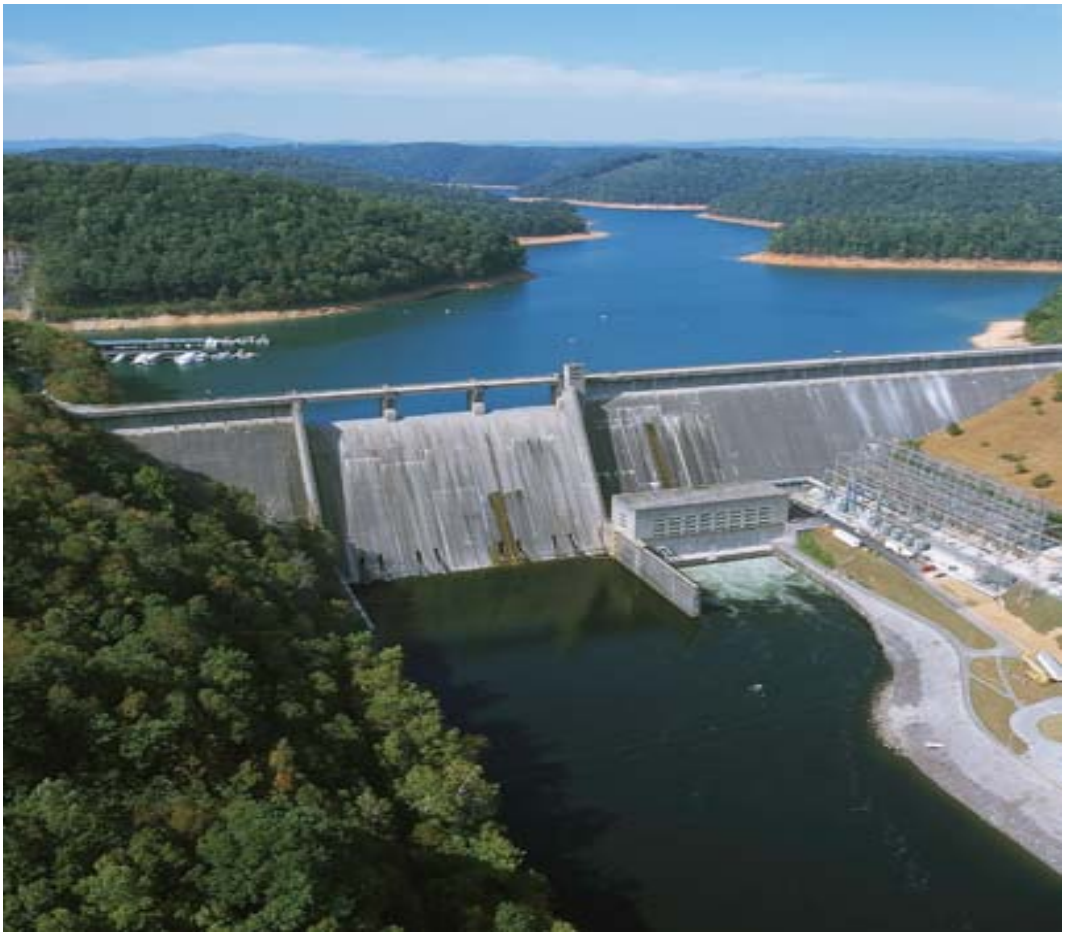

a) Withtwo reasons suggest the type of photograph shown above.

b) What is shown in the picture?

c) What is the main function of that feature shown in photograph?

d) Apart the main function you mention above, there are other functions on this place mention them.

e) Give any thee challenges which may face above place.

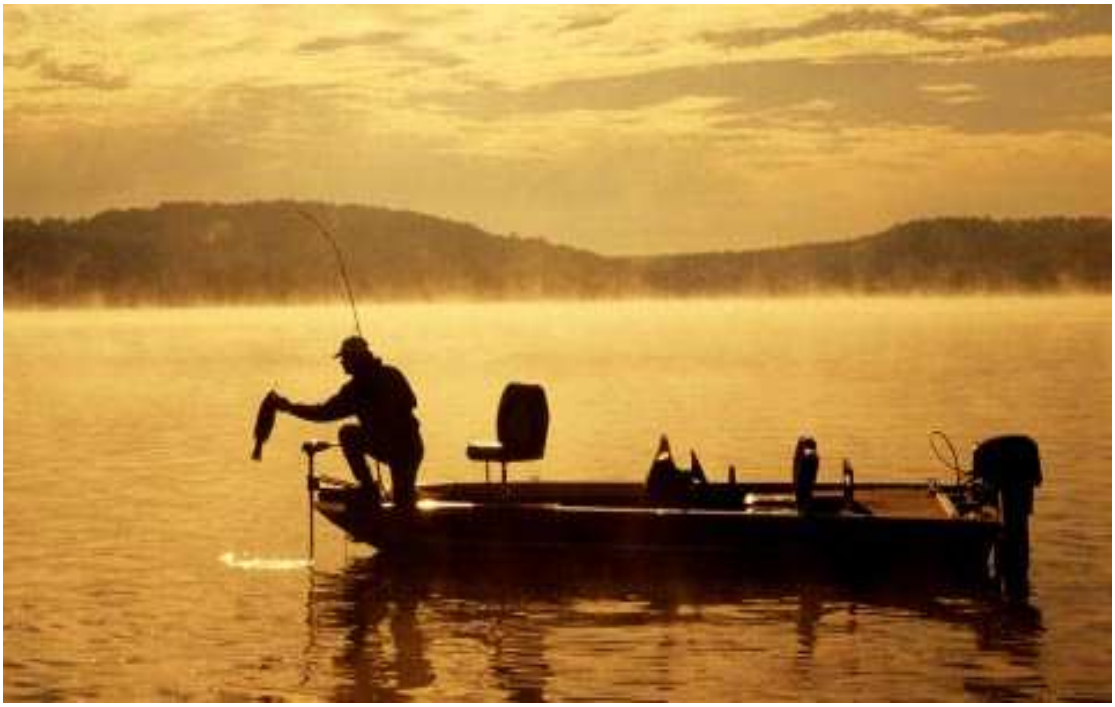

a) With two reasons what is the type of photograph shown above?

b) What is the activity done in the photograph?

c) Briefly explain three challenges facing that activity in the photograph above.

d) How the above activity can be improved?

e) In Tanzania where does that activity is dominant?

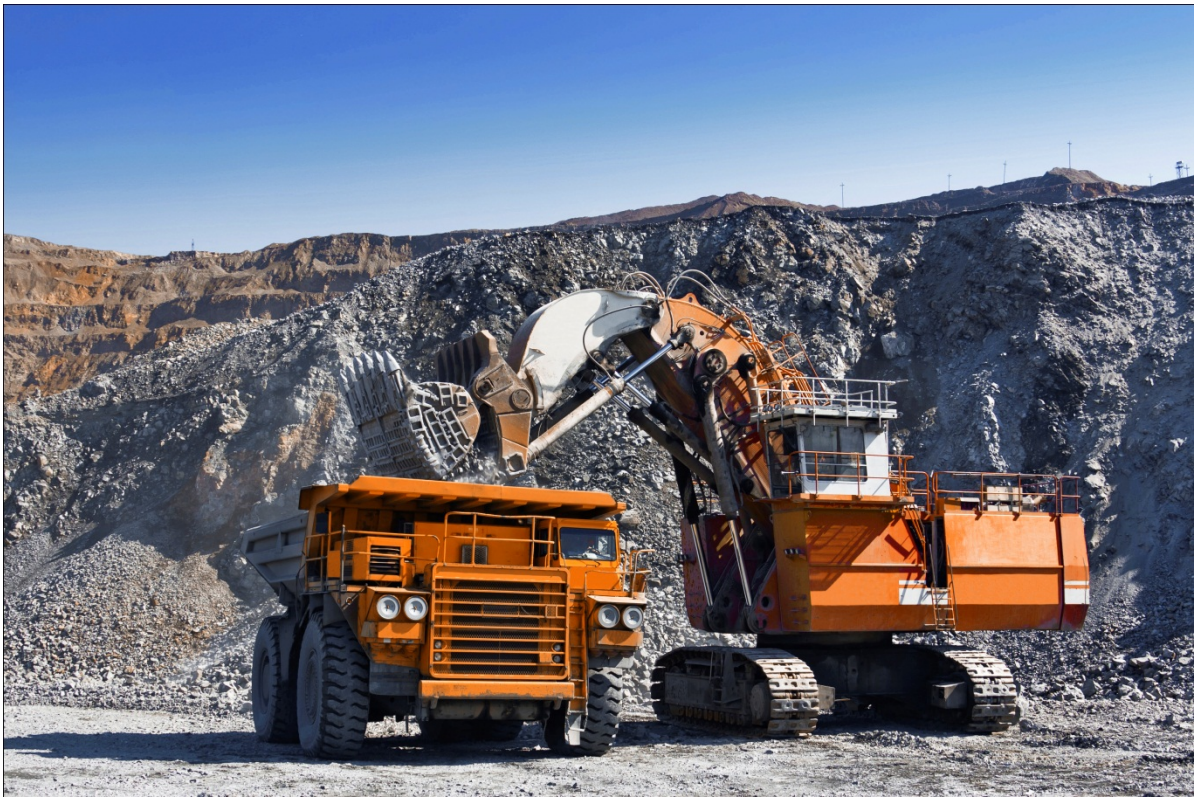

a) With three reasons what is the type of photograph shown above?

c) What is the activity done in the photograph?

c) Does that activity is safe for environment? Why?

d) What are three challenges facing the above activity?

e) In Tanzania where you can find such activity done?

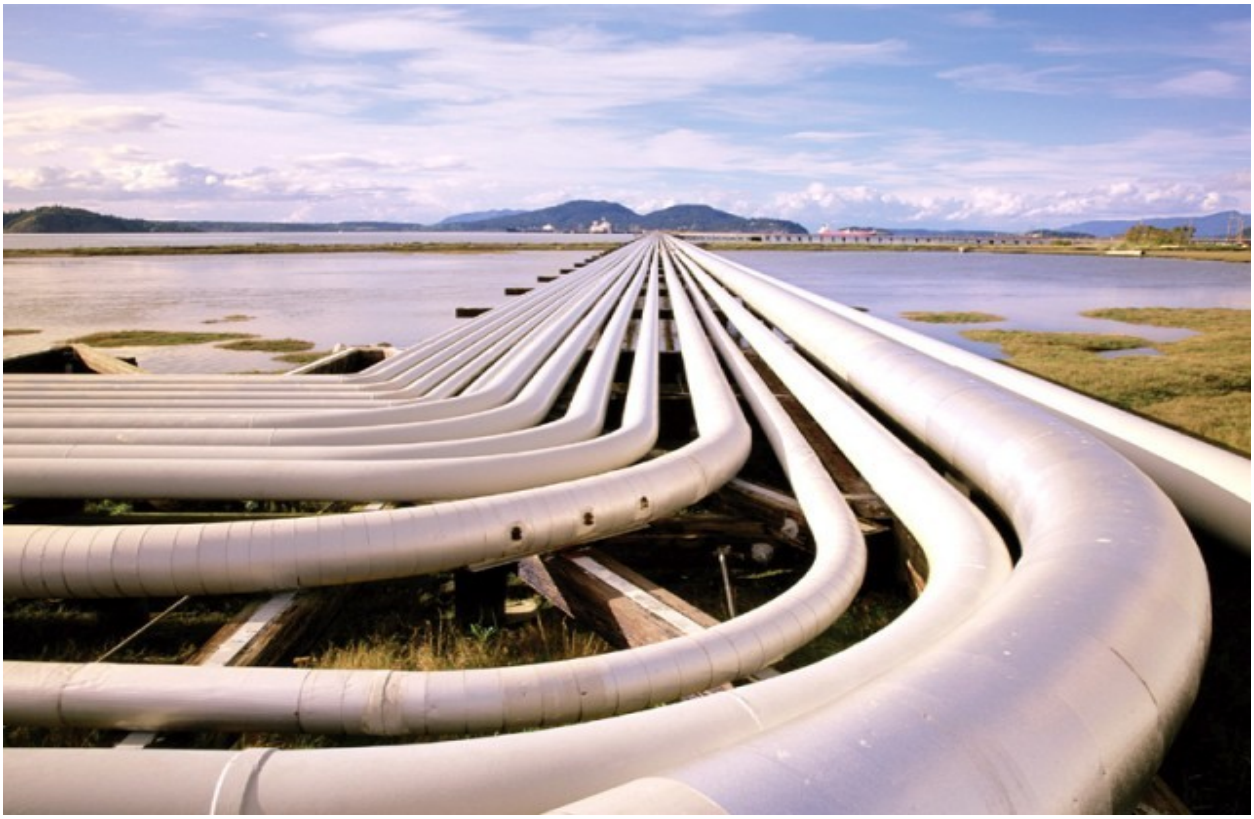

a) With three reasons what is the type of photograph shown above?

b) What is the type of transport shown above?

c) Briefly explain the challenges facing that transport system for African countries like Tanzania.

d) What are the products that can transported in such a way?

e) What are the advantages of this way of transport?

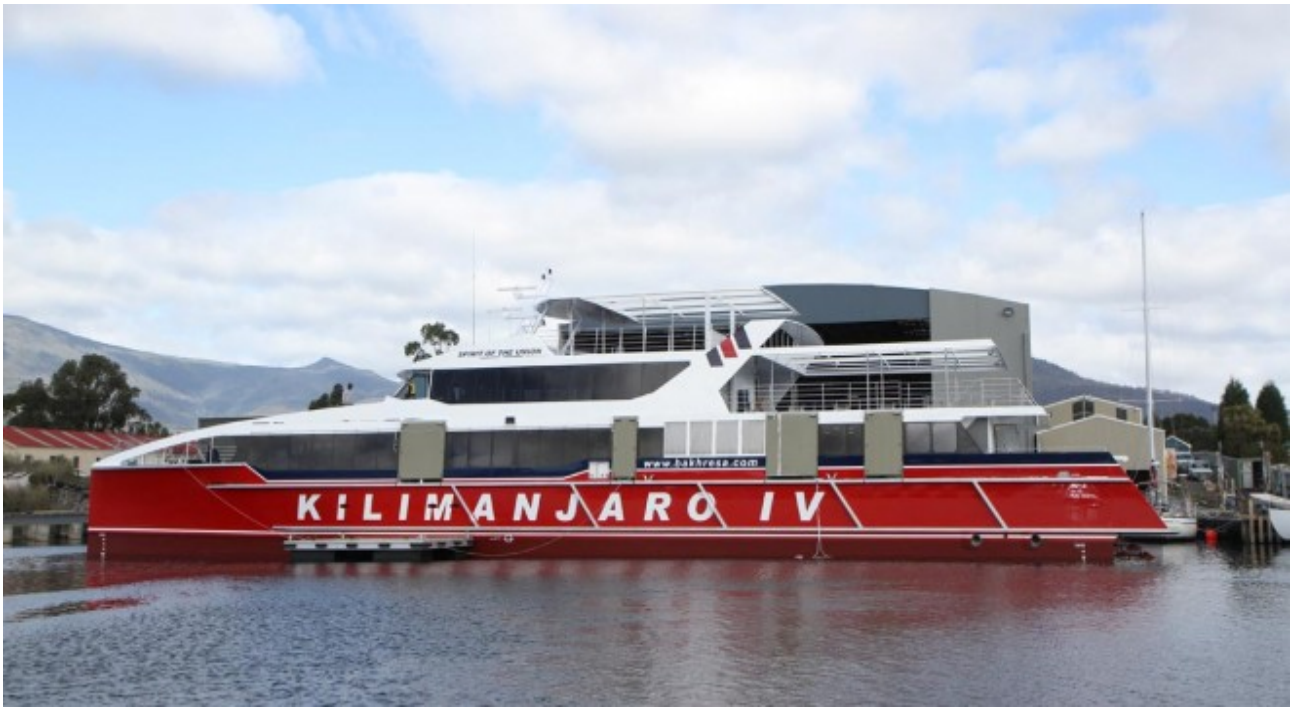

a) With two reasons what is the type of photograph shown above?

b) What is the activity done in the photograph above?

c) What are the three advantages and three dis advantages of that activity?

d) What are the steps can be done to make that activity good and safe?

e) In Tanzania where such activity is dominant?

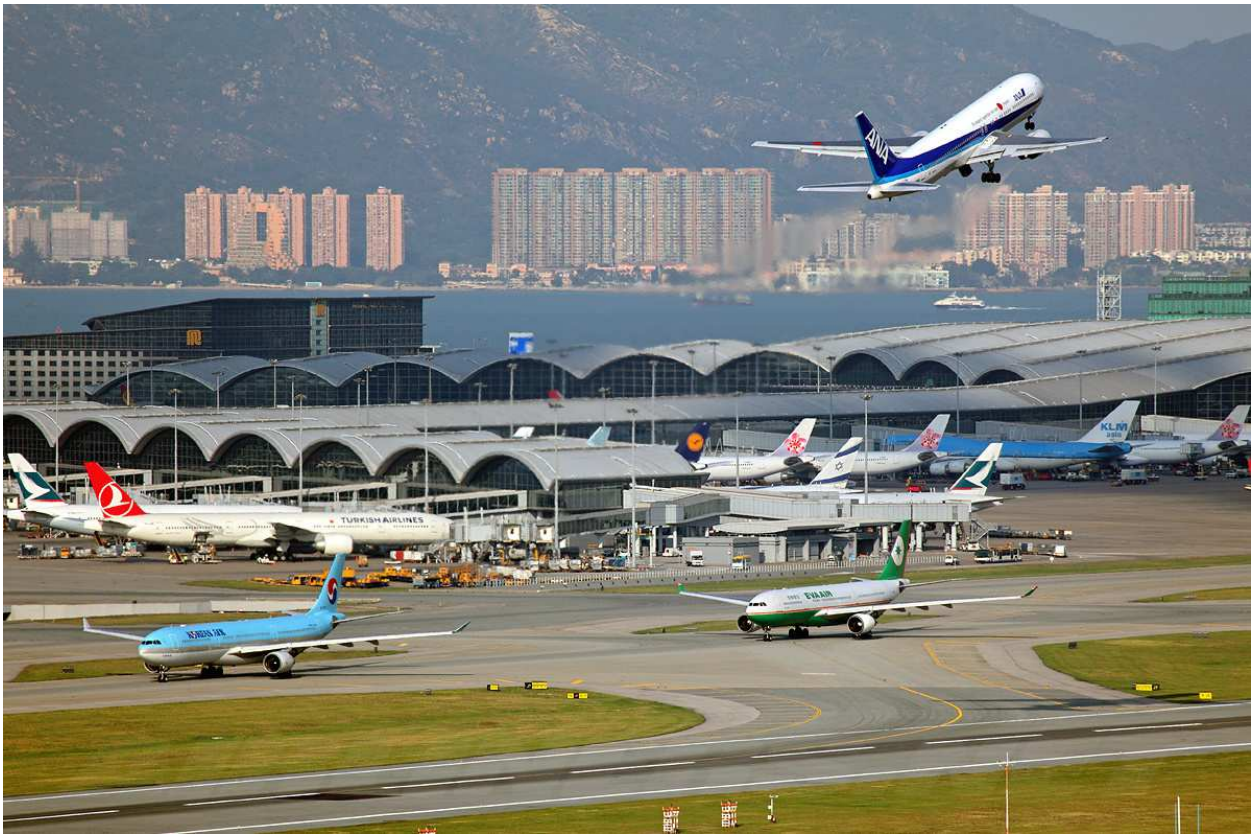

a) With two reasons what is the type of photograph shown above?

b) What is the activity done on the above photograph?

c) What are the three advantages and three dis advantages of the activity above?

d) Apart from the accident what is the other main problem may face such type of activity?

e) What is the step must be taken to alleviate that problem in (d) above

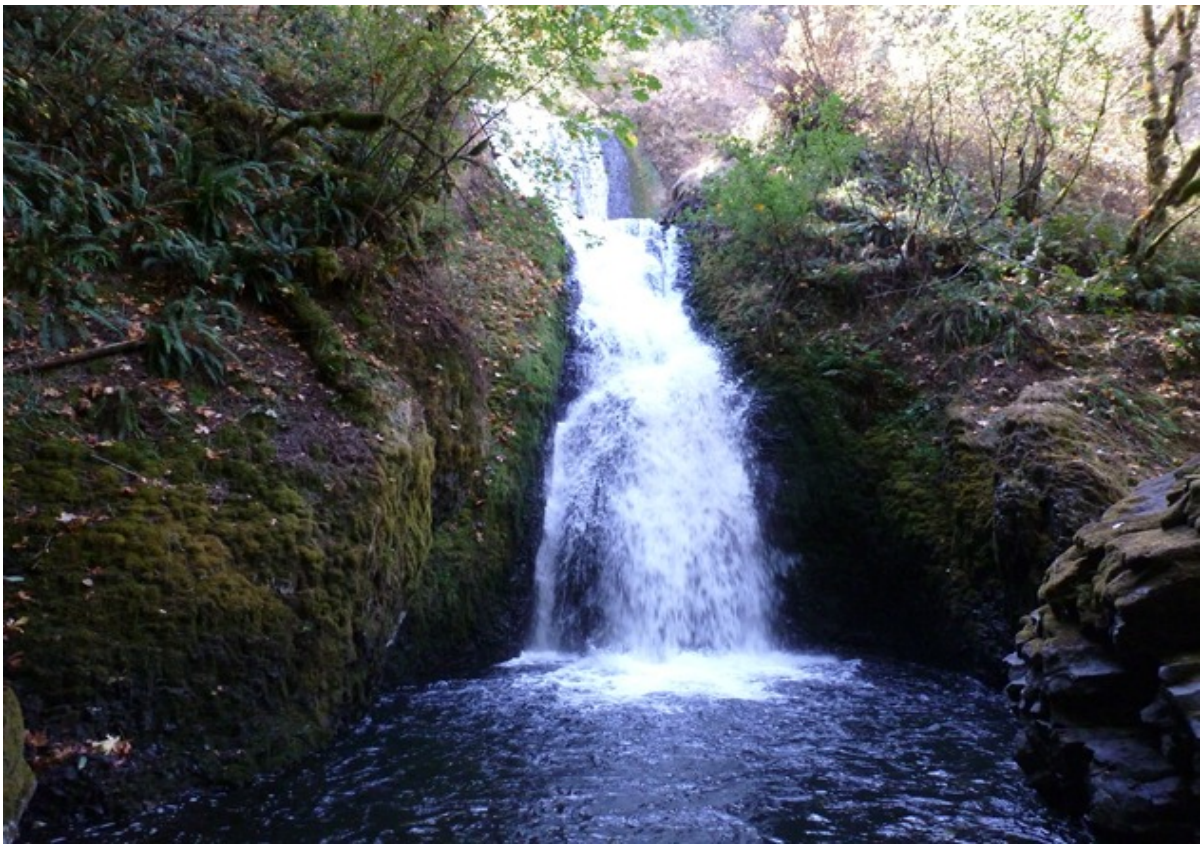

a)

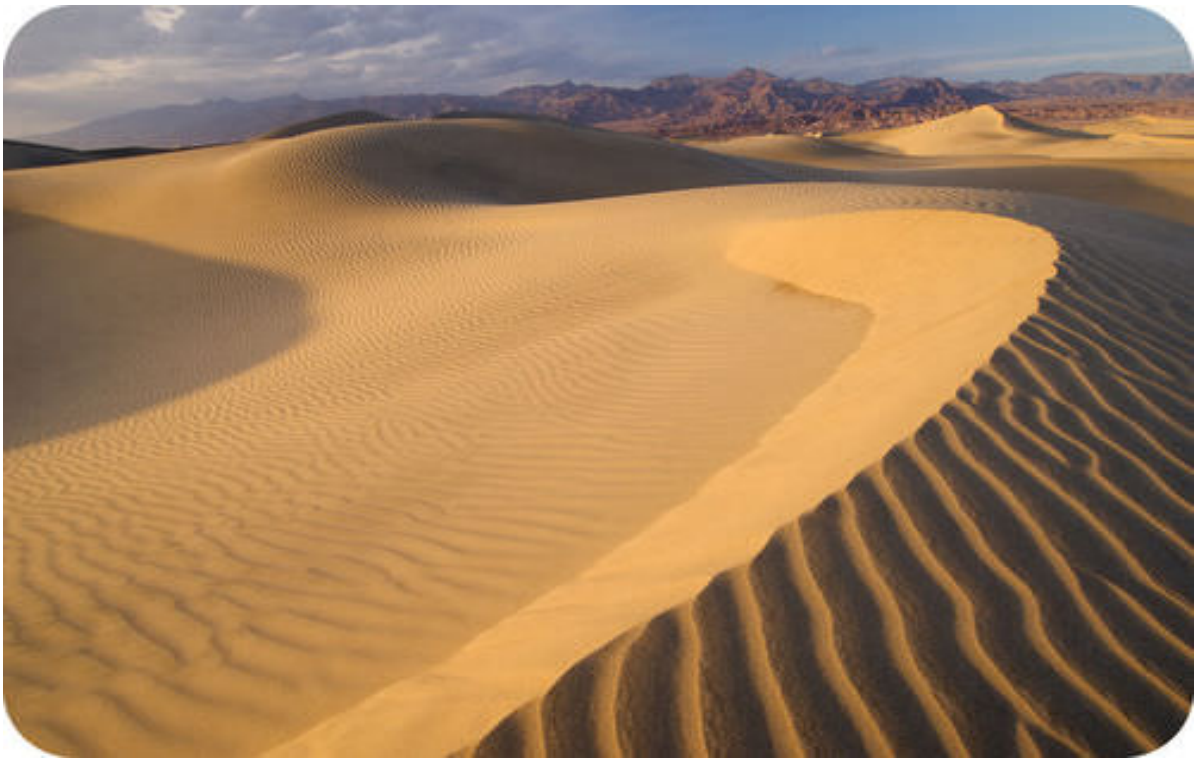

In which stage of that physical feature is?

b) Briefly explain any three features can be formed at that stage.

c) What are the three challenges facing that physical feature shown above?

d) In Tanzania that physical feature can be found in many regions, mentionsat least three.

d) What are the uses of the above Physical feature?

a)

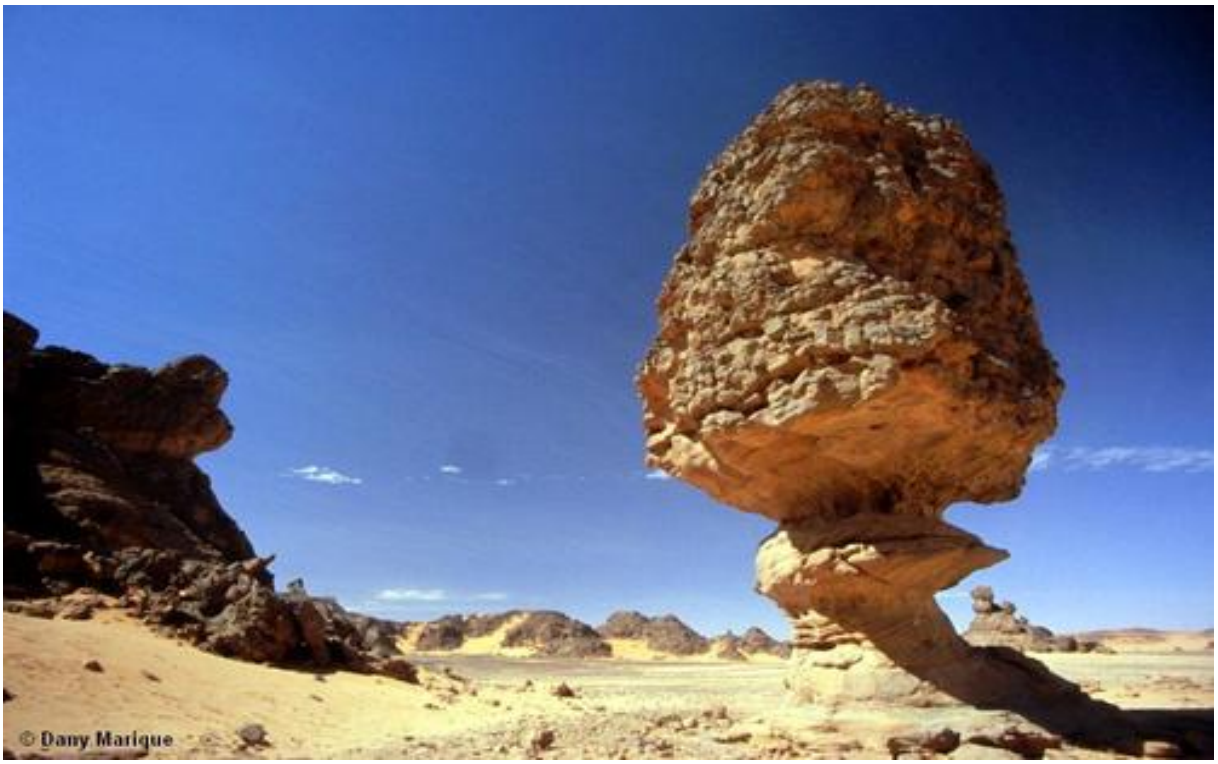

With two reasons what is the type of photograph shown above?

b) What is the physical feature shown in the photograph?

c) How it is formed?

d) What is the agent for the formation the above feature?

e) What is the three importance of the above feature?

a)

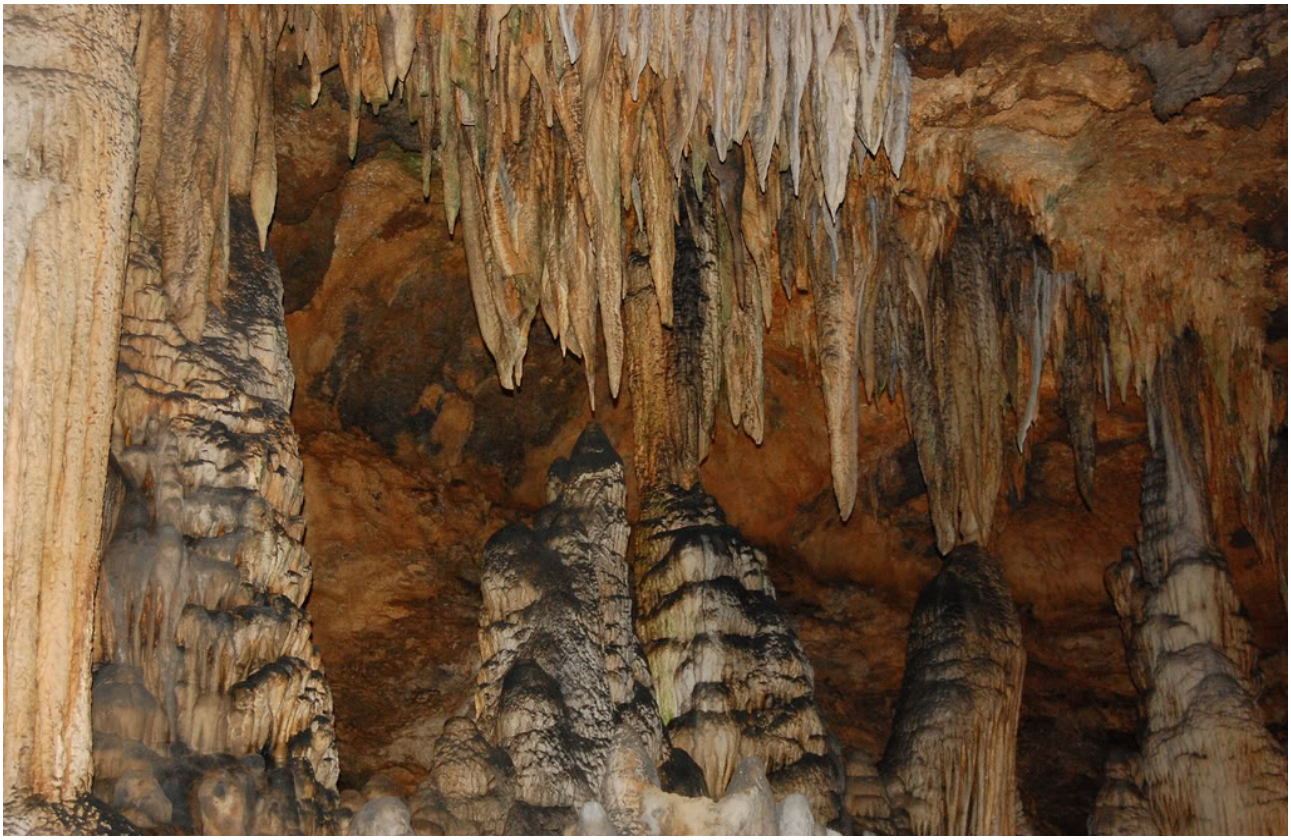

With two reasons what is the type of photograph shown above?

b) What is the feature shown in the photograph above?

c) Briefly explain the action happen to form that feature.

d) In which area where by the above feature is dominant?

e) Why does that feature become thin at the base and wider at the top?

a)

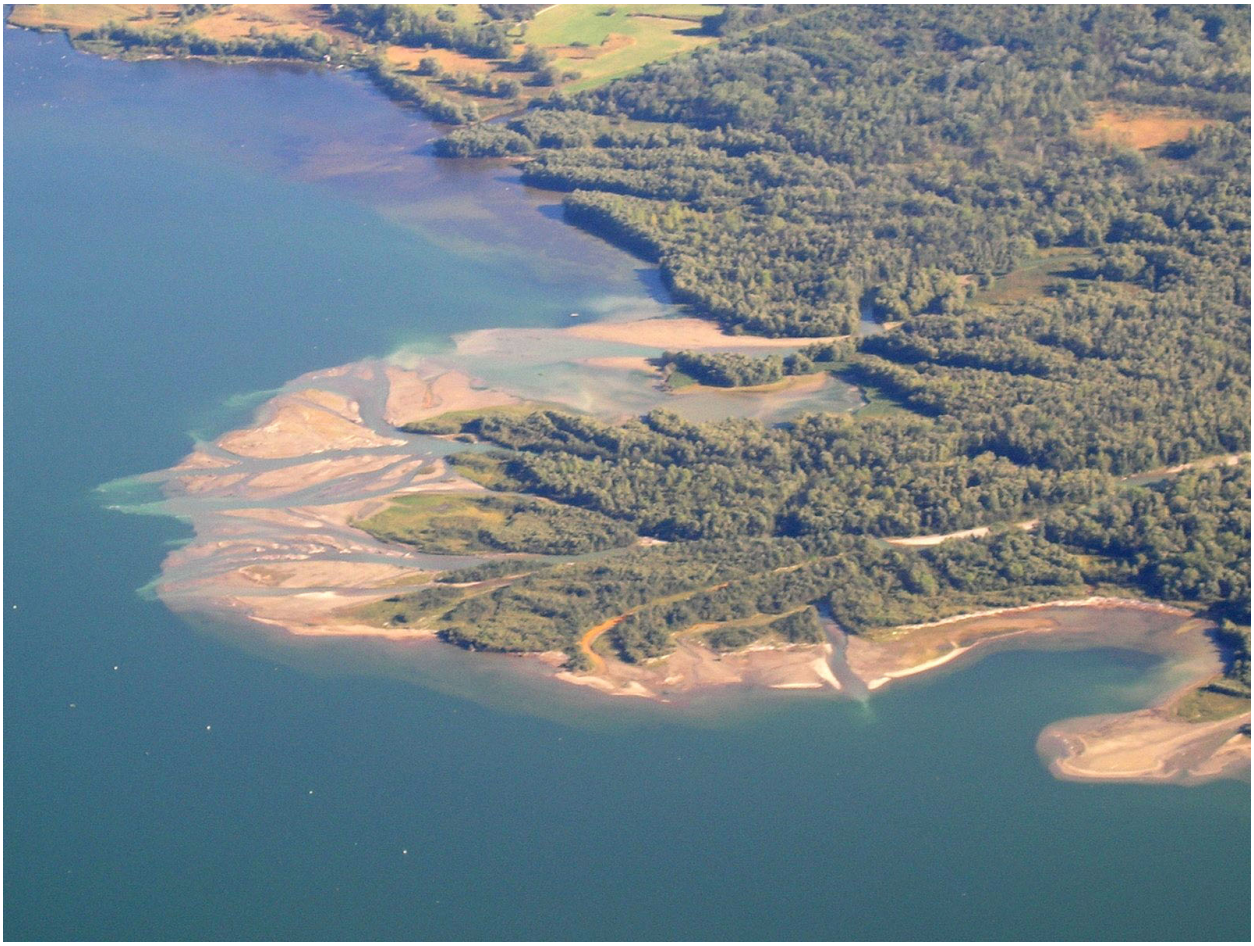

What is the feature shown in above photograph?

b) What are the types of rocks can be found on that area?

c) Apart from the feature shown in the photograph what is the other three features can be found in this place

d) In Tanzania where you can find such place?

d) What is the importance of that place?

a)

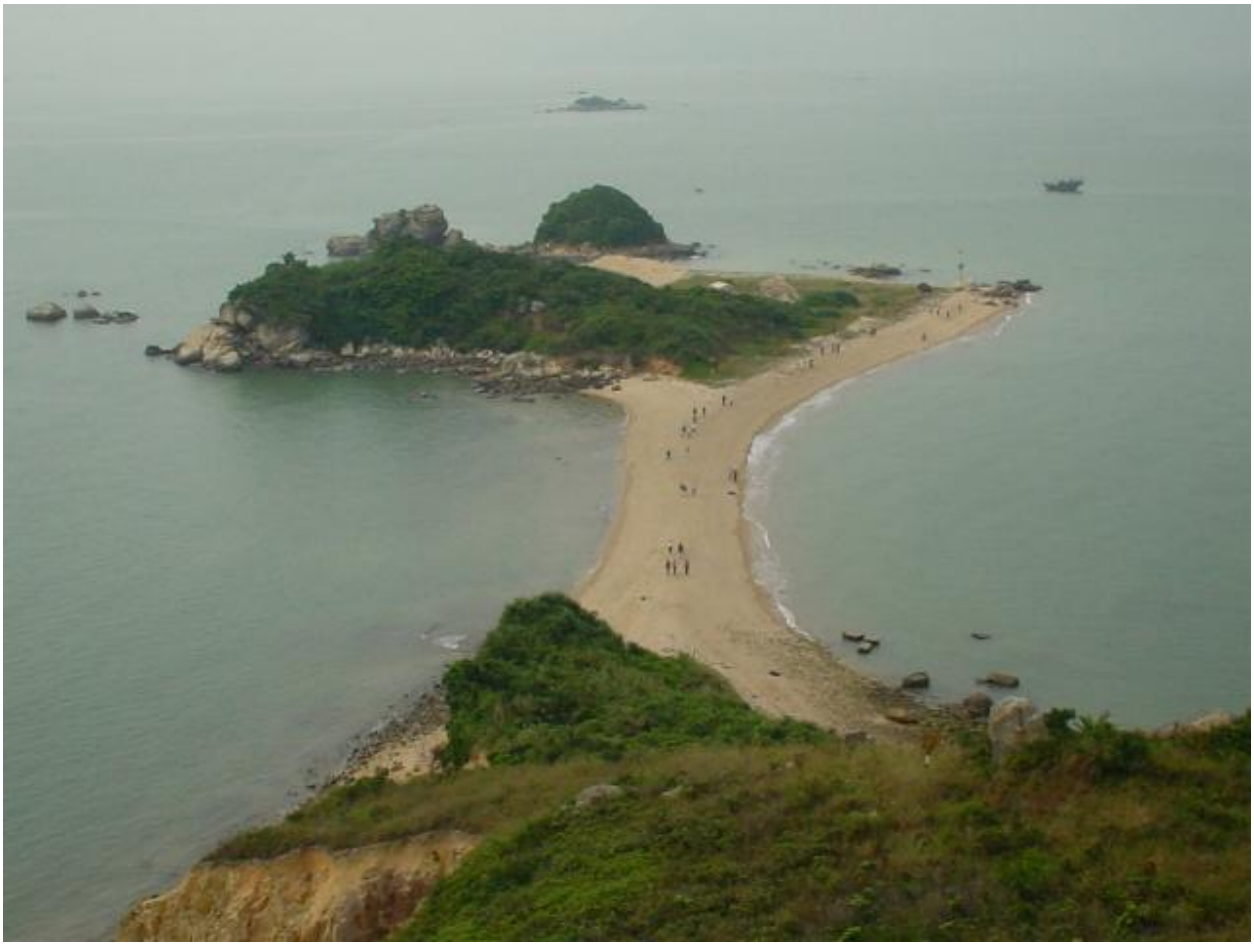

With two reasons what is the type of photograph shown above?

b) What is the physical feature found in the above photograph?

c) How does that feature formed?

d) What is the importance of that area in economic development?

e) How does the sand reach there?

a)

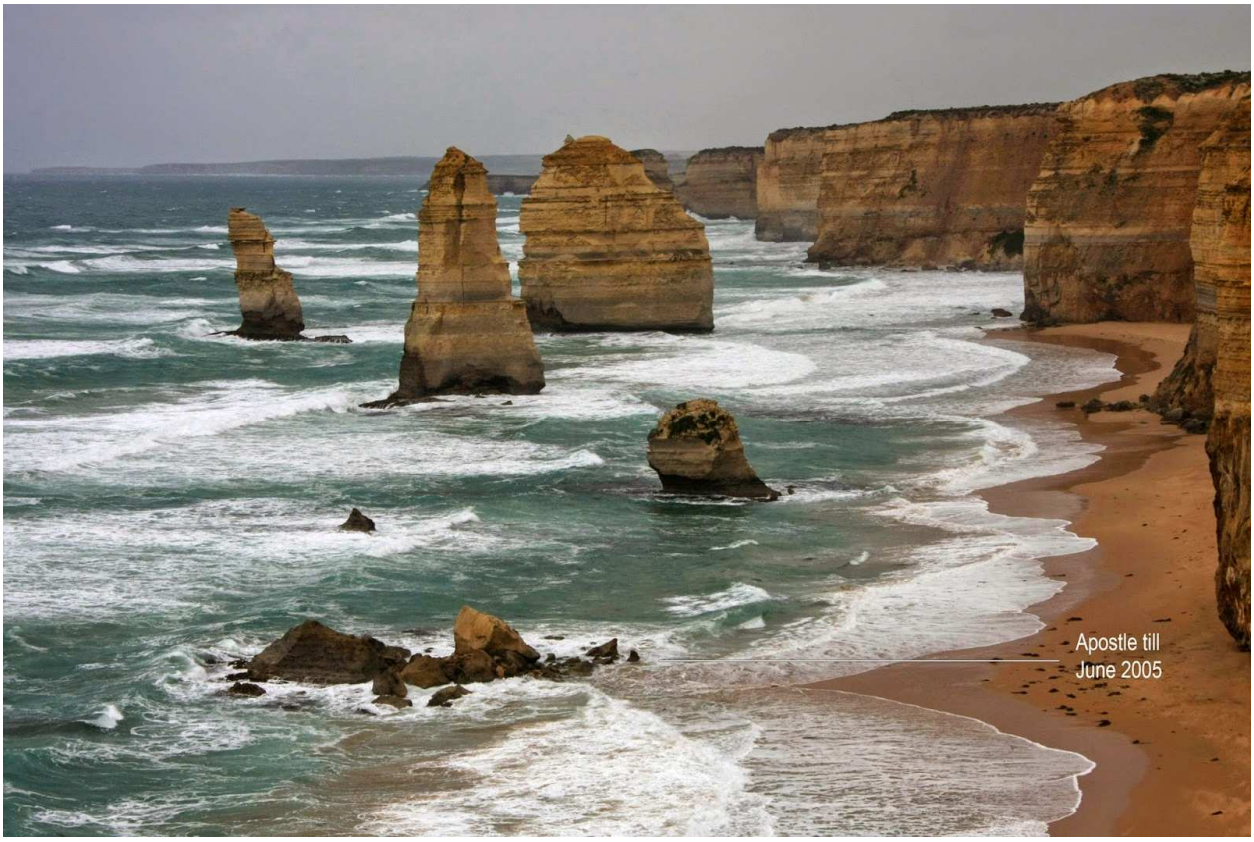

With two reasons what is the type of photograph shown above?

b) What is the feature found on the photograph above?

c) Briefly explain how it is formed?

d) What is the importance of such feature above?

e) What should happen at the time of high tides?

a)

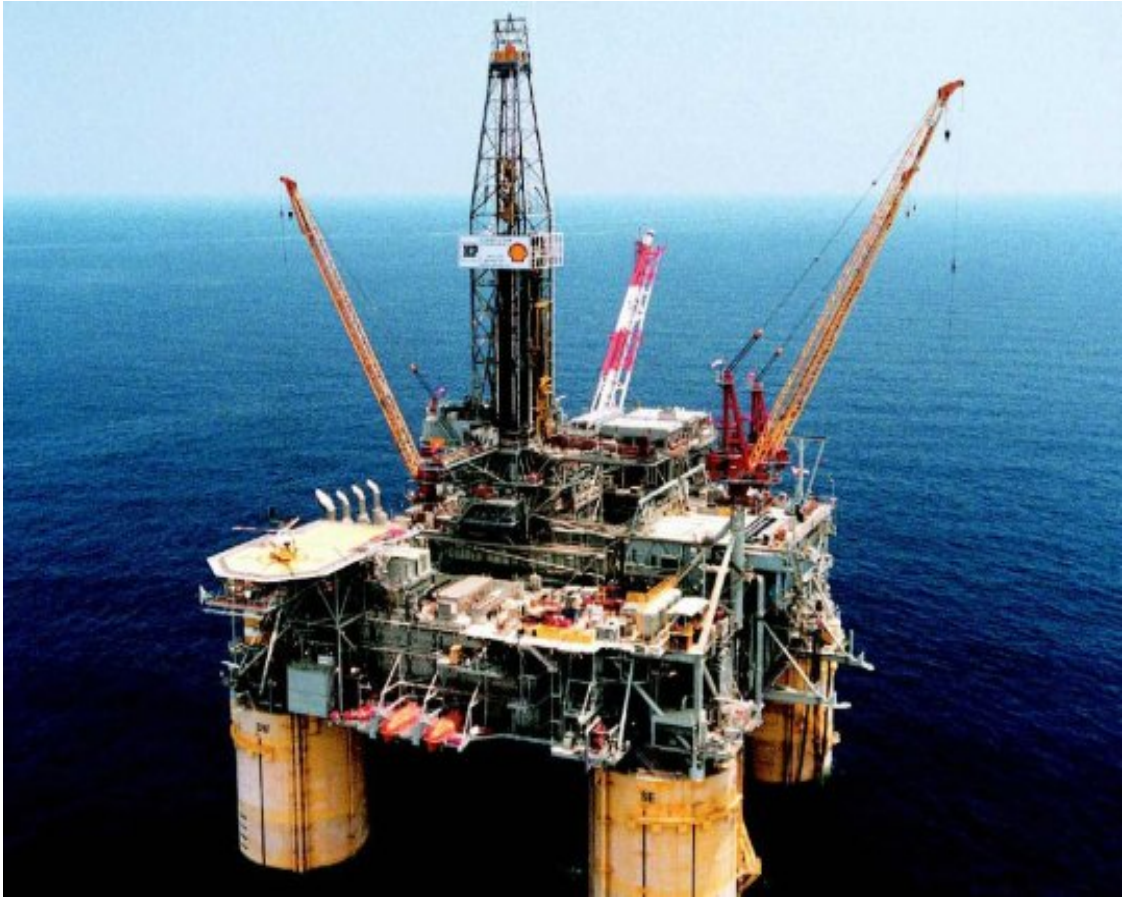

How does that lanform appear as it is?

b) Name any hthee physical features can be found at that plce.

c) What is the economic importace of that place?

d) Where you can find such place in the continent?

e) How does that area can be reback as it was before?

a)

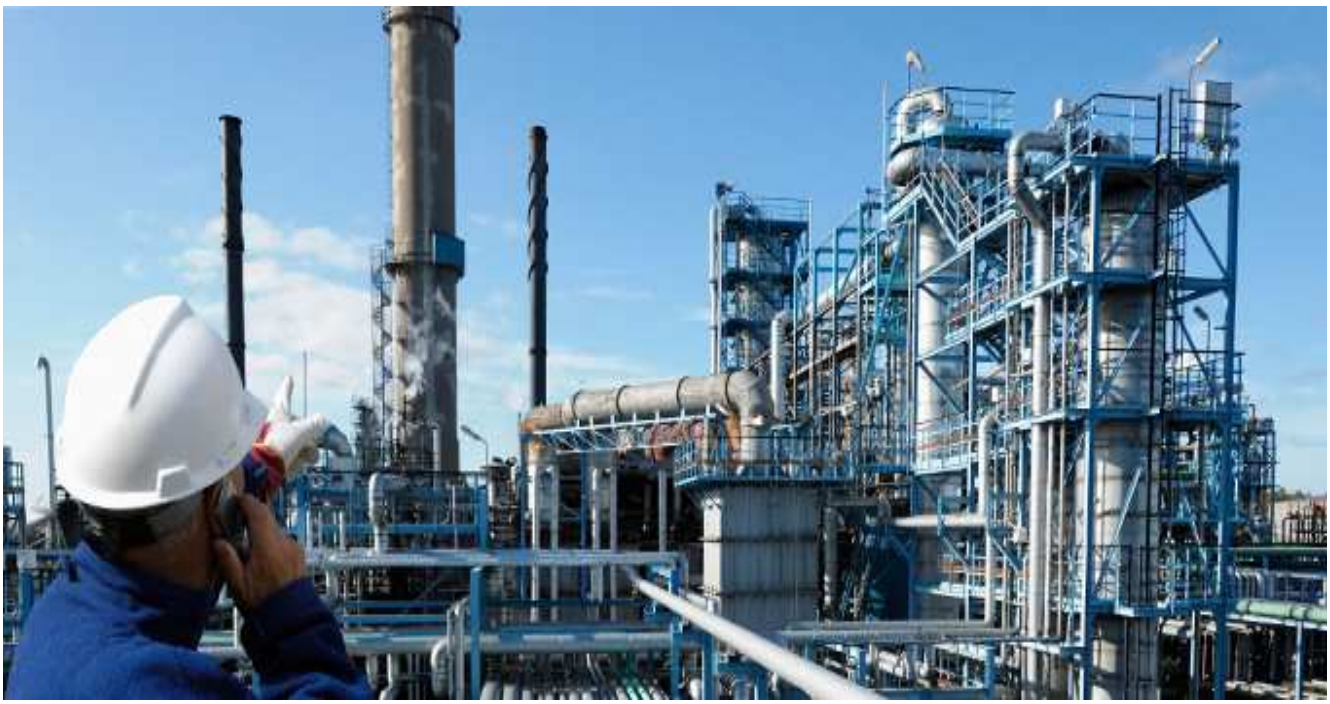

With two reasons what is the type of photograph shown above?

b) What is the activity shown in the photograph?

c) What are the problems caused by such activity?

d) Briefly explain three importance of such activity.

e) Does Tanzania is ready to take off such activity? Give three reasons for your answer?

a)

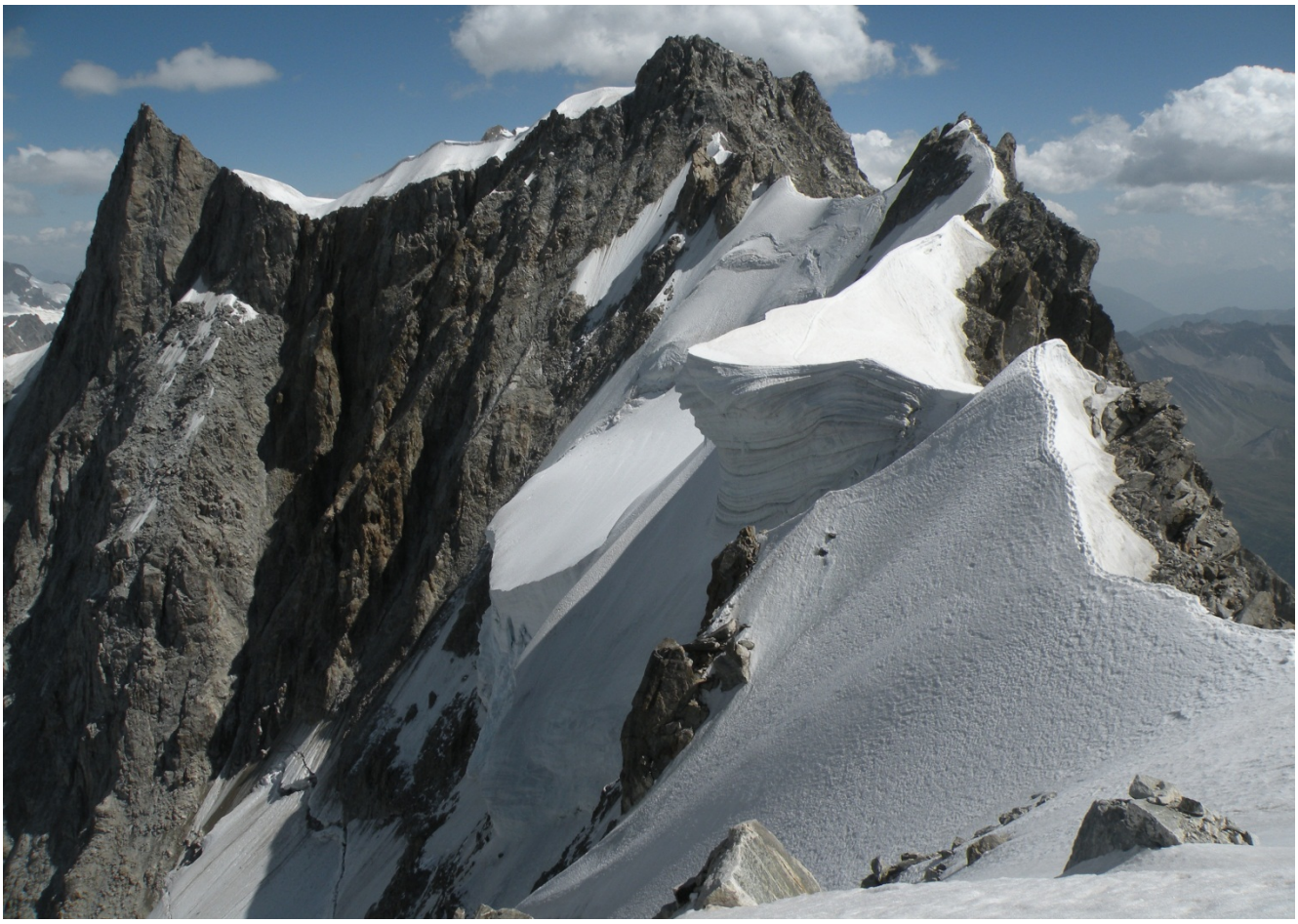

What is the importance of that sector in developing countries like Tanzania?

b) What is the four challenges facing that sector?

c) Mention the three steps that can improve such sector?

d) Briefly explain three environmental problems that can cause by that sector above.

e) Does Tanzania is ready to take off with that sector? Give any three reasons for your answer.

a)

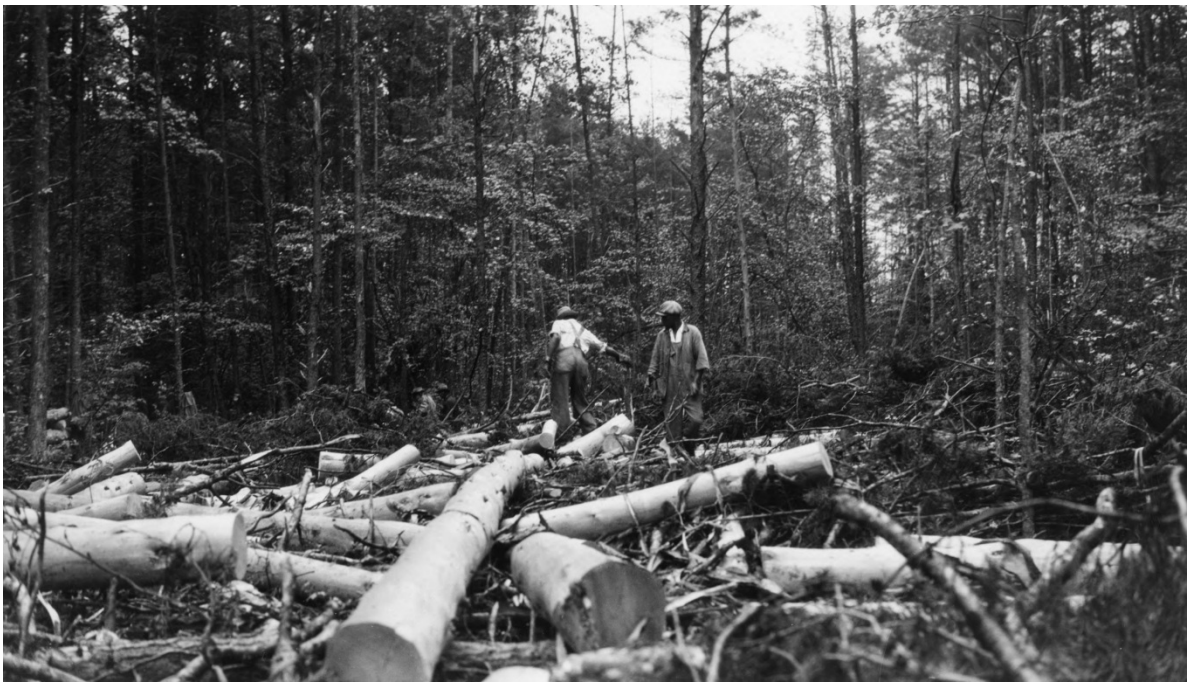

What is the action that can cause the above land form?

b) Name three features can be formed at that area?

c) What is the three importance of that place?

d) Why the white appearance is dis appear?

e) At which latitude this place can be found?

a)

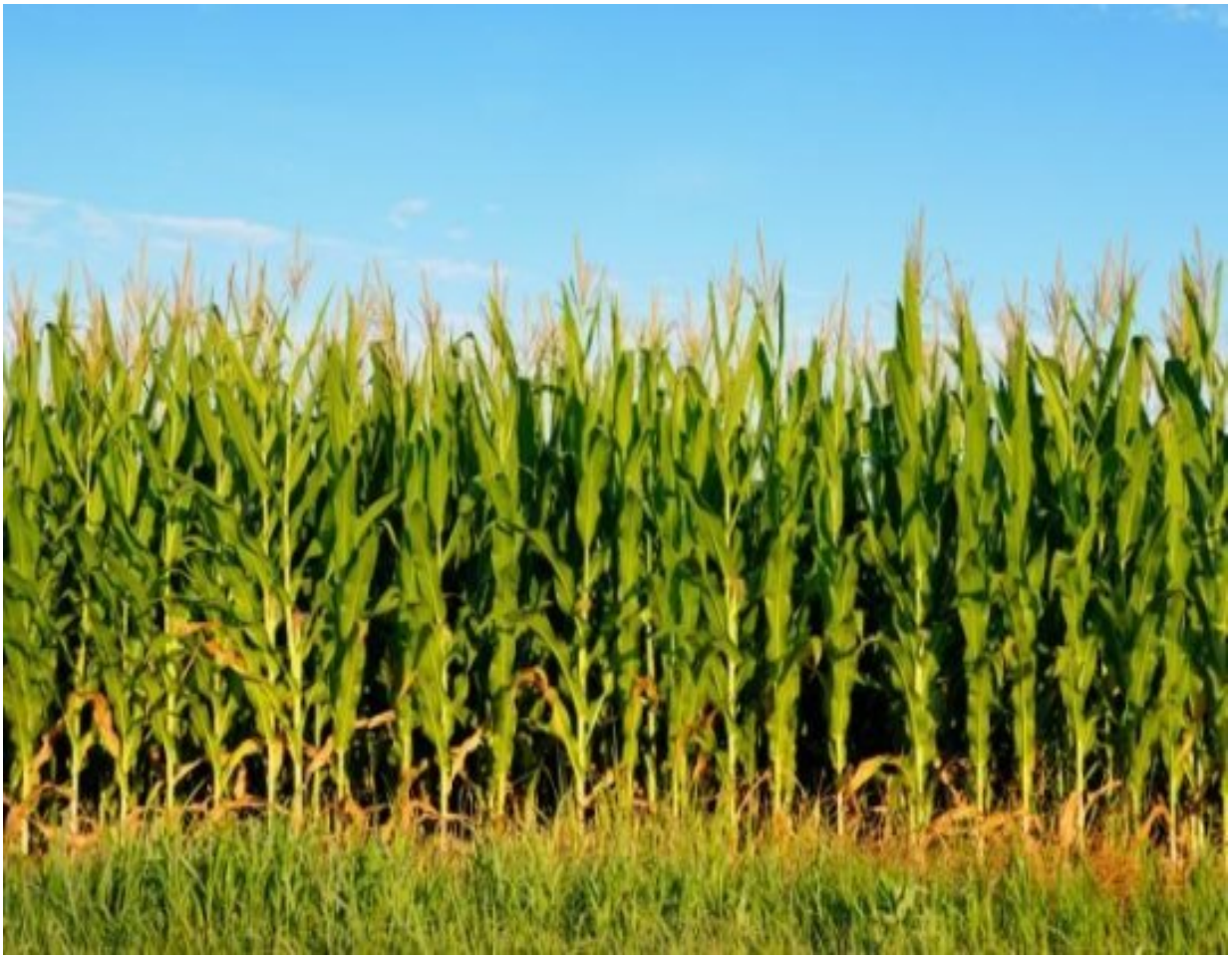

With two reasons what is the type of photograph shown above?

b) What is the activity going on in the photograph?

c) What is the impact of such activity (b) above?

d) What is the alternative which can replace the activity above?

e) How cans that place can be back as it was before?

a)

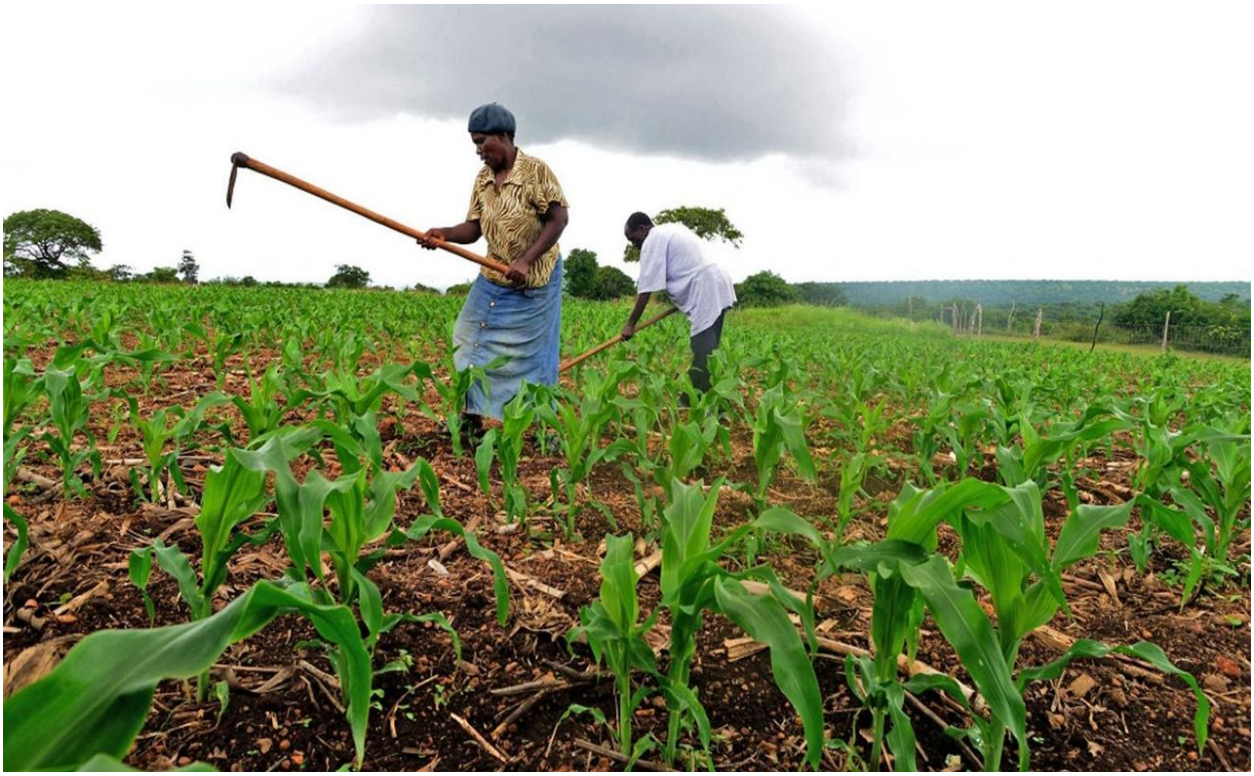

With two reasons what is the type of photograph shown above?

b) What you can see in the photograph?

c) What is the condition for the growing of what you can see?

d) Give out any three uses of that product above.

e) In Tanzania in which three (3) regions is the father of that product?

a) With two reasons what is the type of photograph shown above?

b) What is the activity shown in the photograph?

c) What are the three advantages and three dis advantages of such activity above?

d) Does the process can bring development? Give reasons for your answer.

e) How is that activity can be improved.

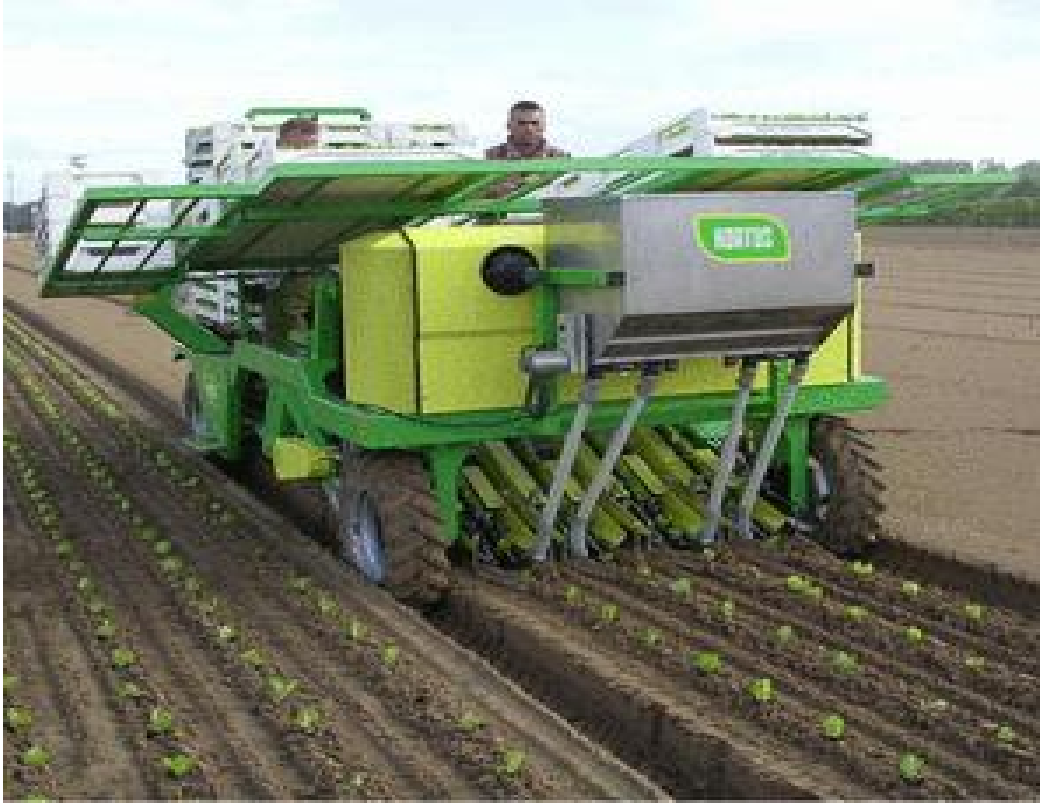

a) With two reasons what is the type of photograph shown above?

b) In which scale that activity is.

c) What are the three advantages and three dis advantages of this scale?

d) Mention any three crops can be grown in such scale type.

e) What are the three economic importance of that activity?

f) Outline Sit measures to be taken so as the activity above to be termed as NationalBackbone of Economy

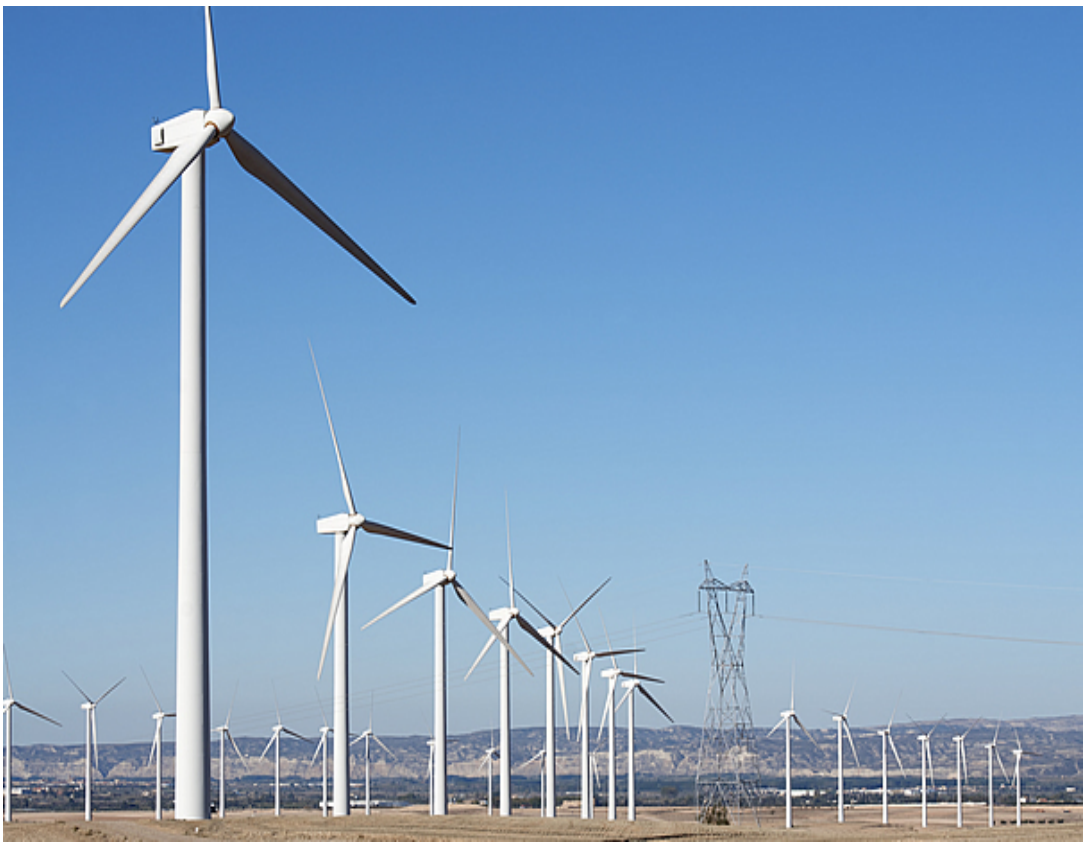

a) With two reasons what is the type of photograph shown above?

b) What is the instrument above used for?

c) Name any other four sources can produce the same as the above do?

d) What are the three challenges that facing the African countries for the product produced above?

e) This is environmental safe compare with others? Give any two reasons.

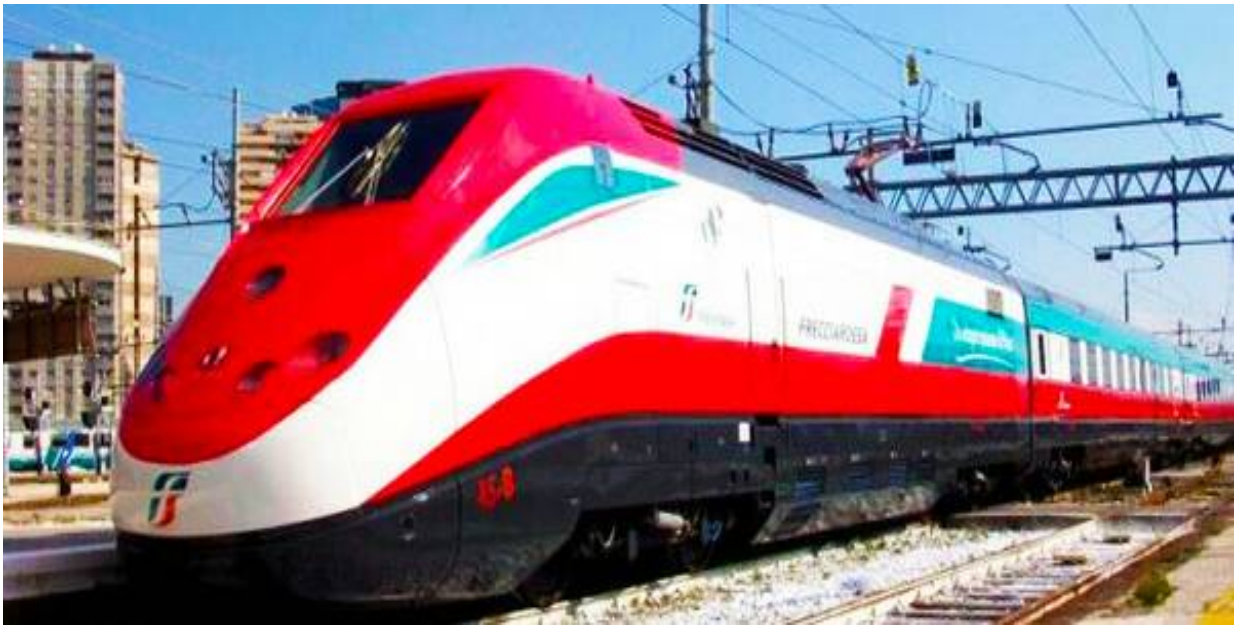

(a) With three reasons what is the type of photograph shown above?

(b) What is the activity shown above?

(c) Briefly explain the three challenges that May facing that standard system of activity for African countries like Tanzania.

(d) How those challenges (c) above can be improved?

(e) What are the four advantages of those above for the socio-economy of a country?

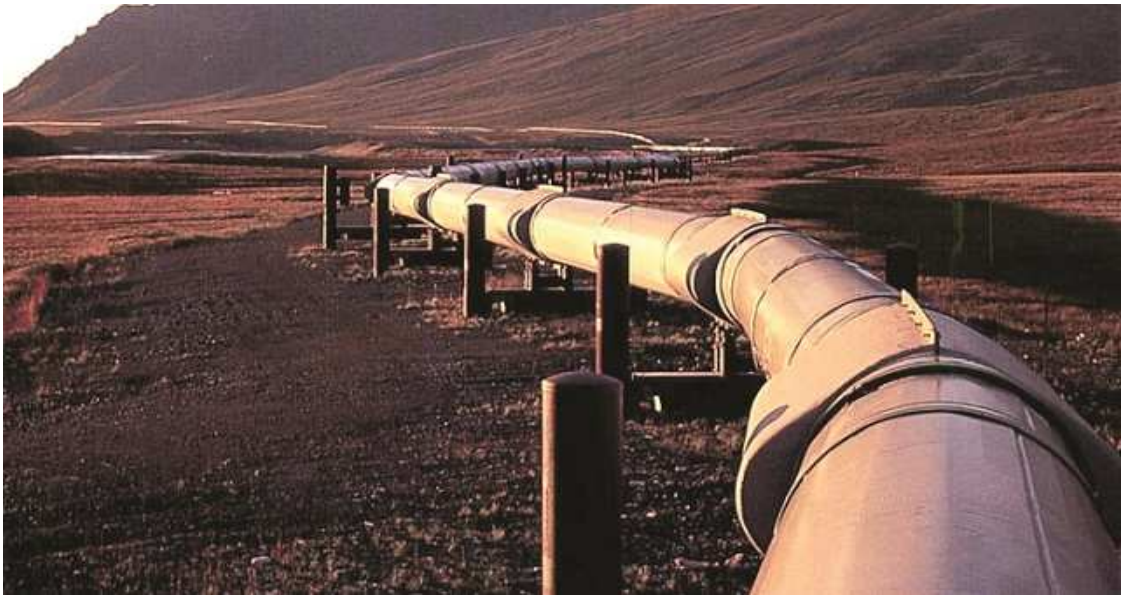

(a) With three reasons what is the type of photograph shown above?

(b) What is the activity shown in the photograph?

(c) Apart from the mutual relation among the countries what are the other three importance of the above activity?

(d) Mention **any three** challenges that may face the above activity and suggest the possible solutions.

(e) In Tanzania where does that activity is in truck?

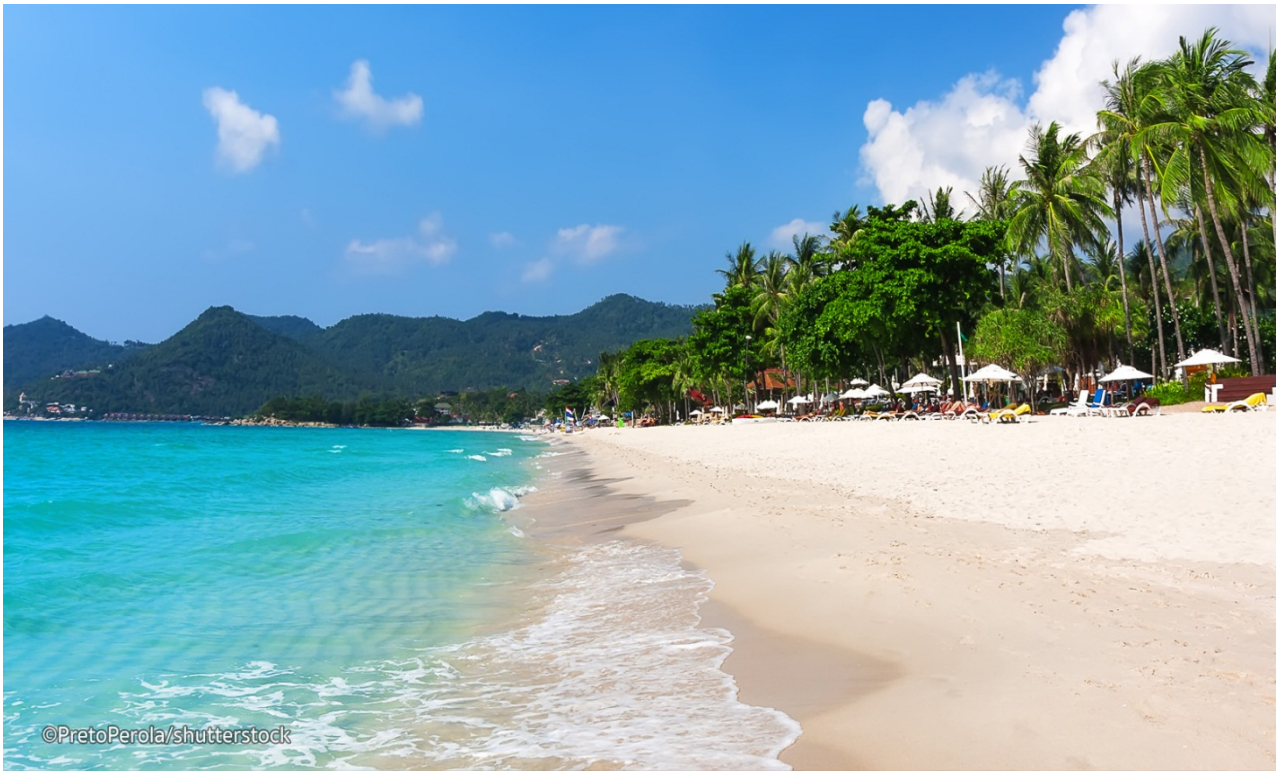

(a) With three reasons what is the type of photograph shown above?

(b) How the feature formed?

(c) The feature has several economic importance. Mention any three of that importance.

(d) What are the three challenges facing the above feature.

e) Suggest the possible solution for the (c) above.

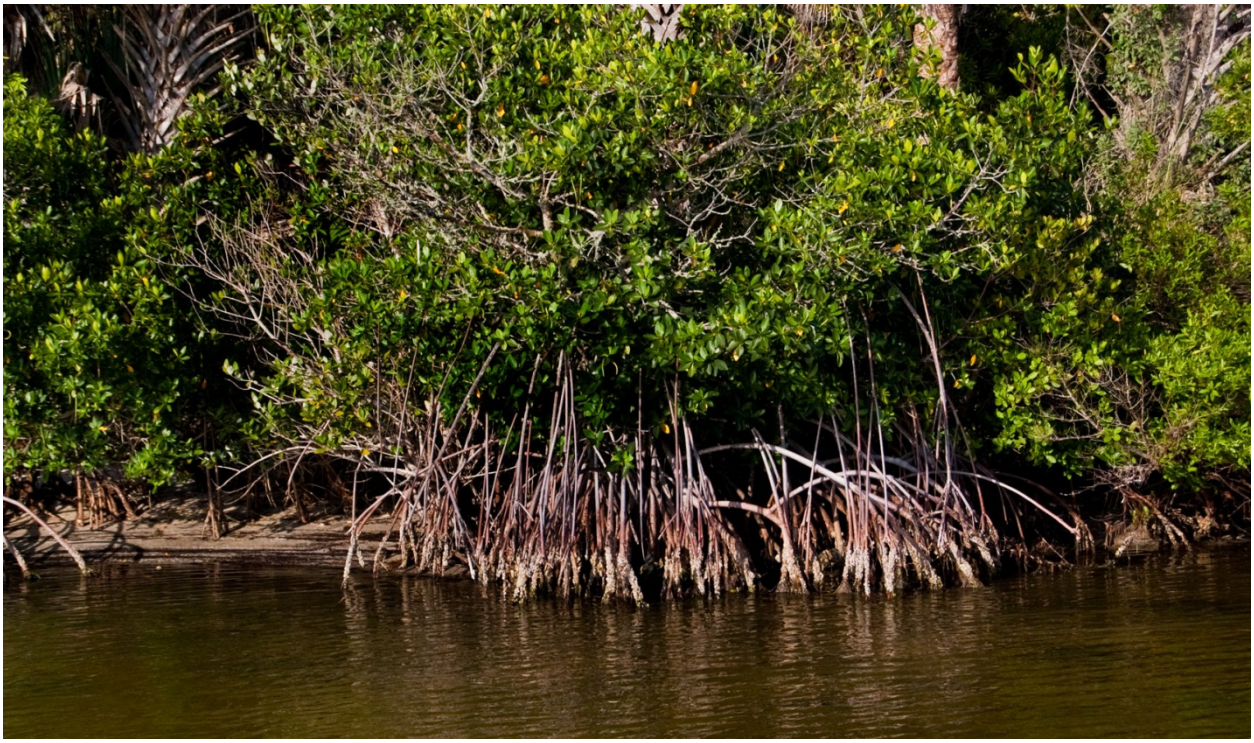

a) With two reasons what is the type of photograph shown above?

(b) What is the type of vegetation found I the photograph?

c) What is the adaptation for the above vegetation?

(d) What is the economic importance for the above vegetation?

e) How can you solve the challenges facing the above vegetation?

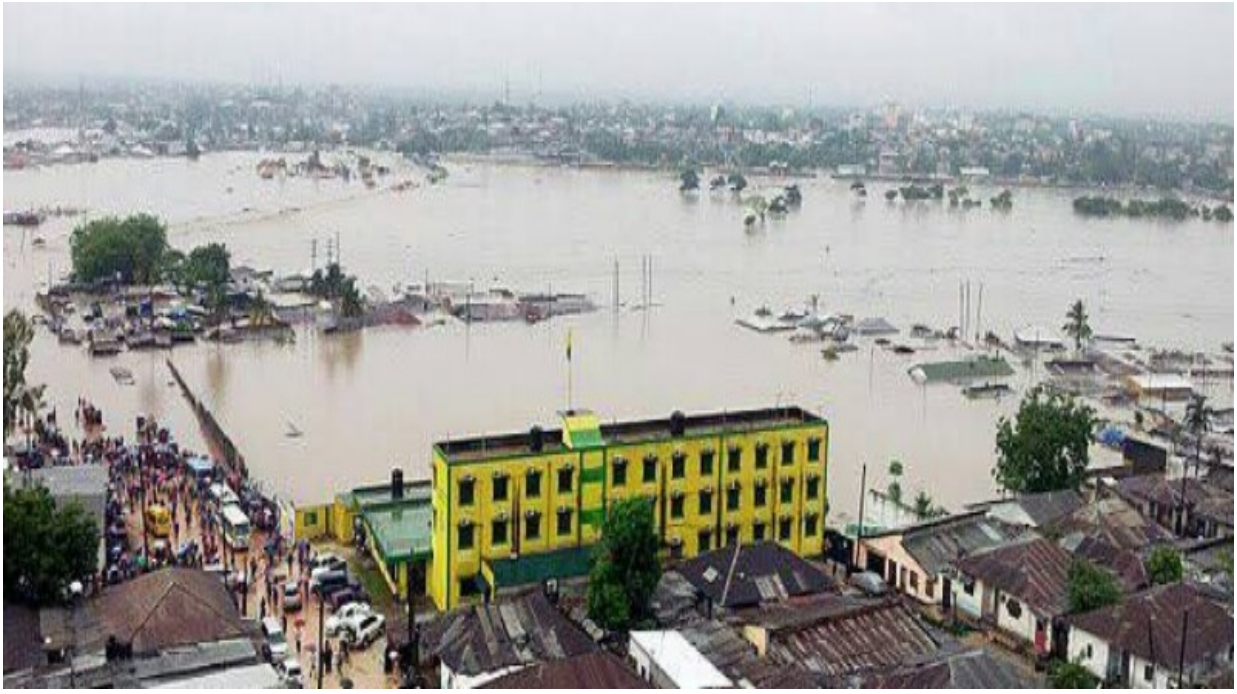

(a) With three reasons what is the type of photograph shown above?

(b) What is the condition facing the above place?

(c) What is Three effects of the condition for the socio economy of the country?

(d) How the human being can result the above situation?

(e) Suggest the possible way to overcome the situation above

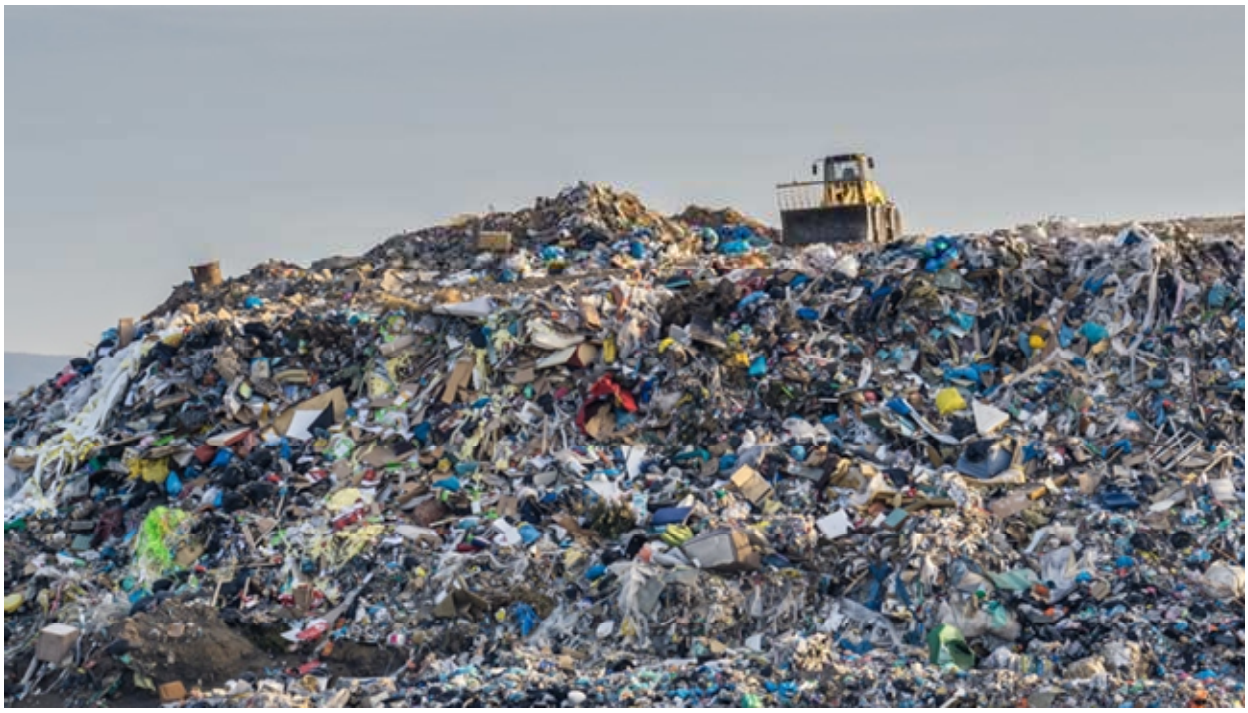

a) With two reasons what is the type of photograph shown.

b) What is the activity take place in above photograph?

c) What is the effect of that activity for environment and community? Gives any three.

d) How does that effect can overcome?

e) Where does that activity is common?

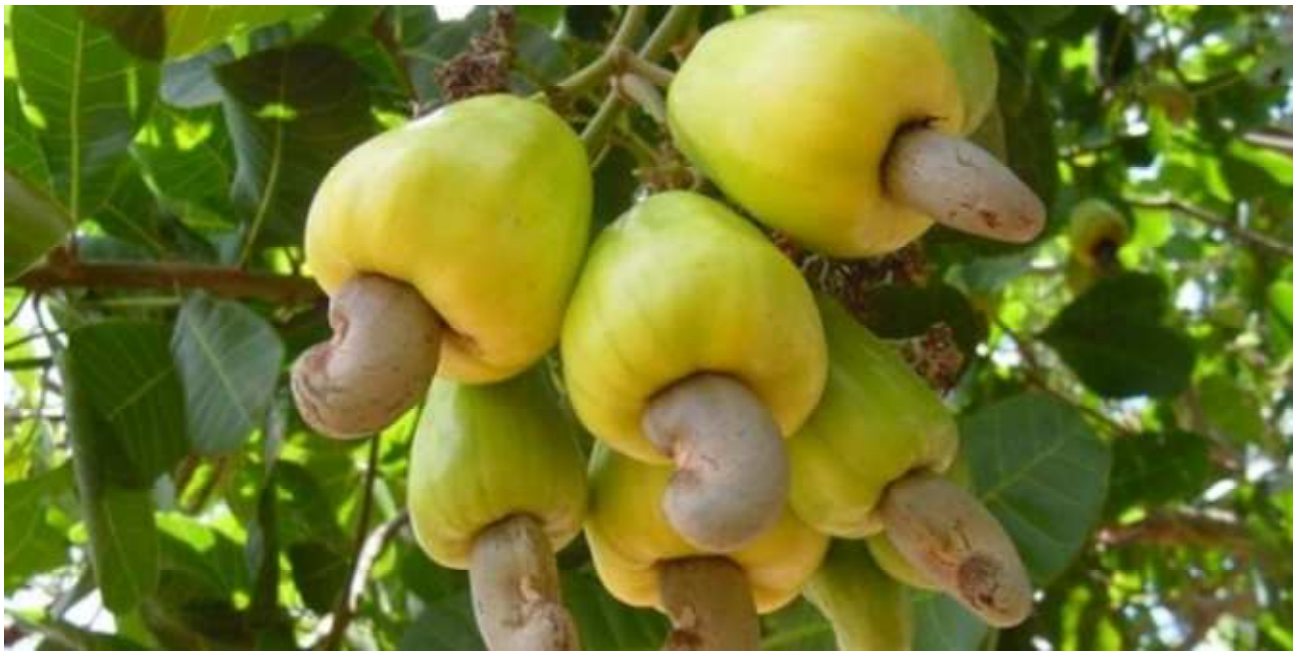

a) With the reasons what type of photograph shown above?

b) What is condition necessary for the growth for the above?

c) The above crop face the various challenges mention any three and How it can be improved?

d) In Tanzania In which regions are the main producers for the above crops.

e) Mention any two uses of the above crop.

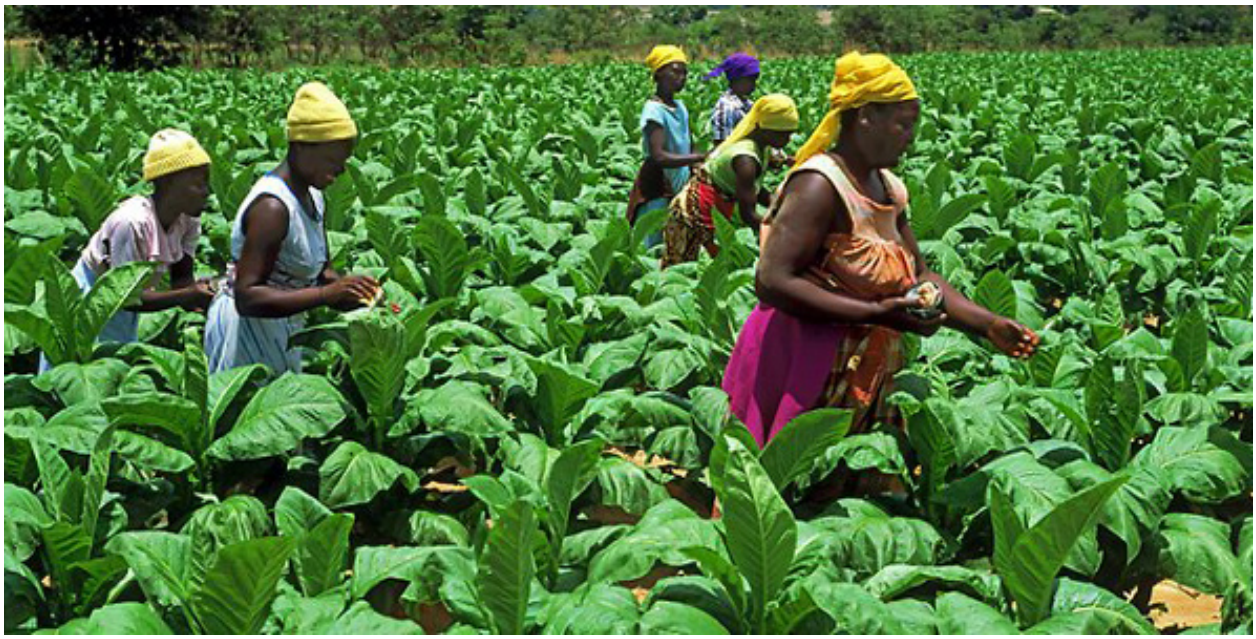

a) With the reasons what type of photograph shown above?

b) What is the condition necessary for the growing of the vegetation above?

c) What is the scale of the production for the product? Give a reason.

d) The above product has any economic importance? If yes mention any three.

e) In Tanzania in which regions are the main producer for the above.

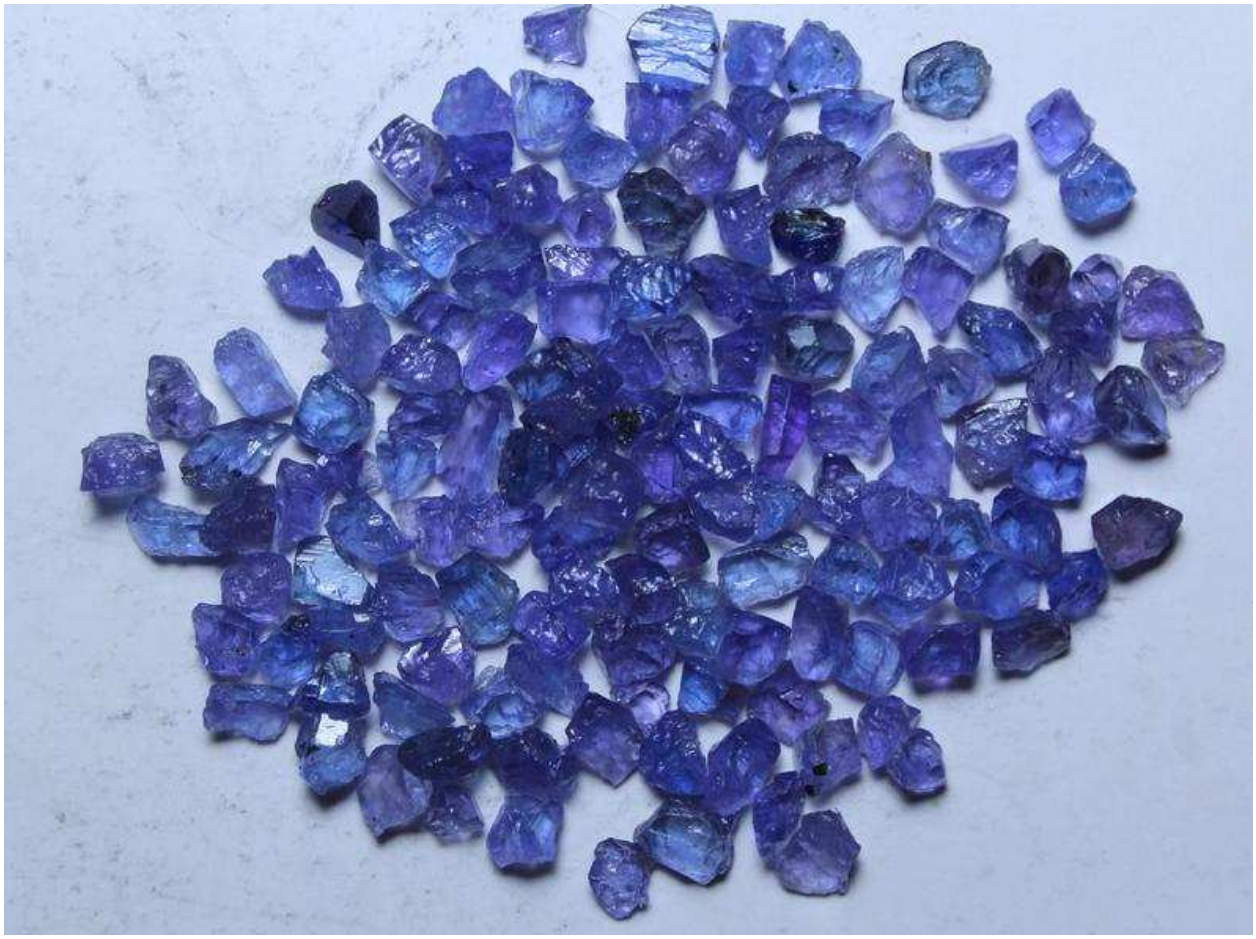

a) What is the product above?

b) Where it is produced in African country?

c) What are the main uses for the above product?

d) Do you think there are any challenges facing the above products? If yes mention any three.

e) Mention three importance of the above product For the national development.

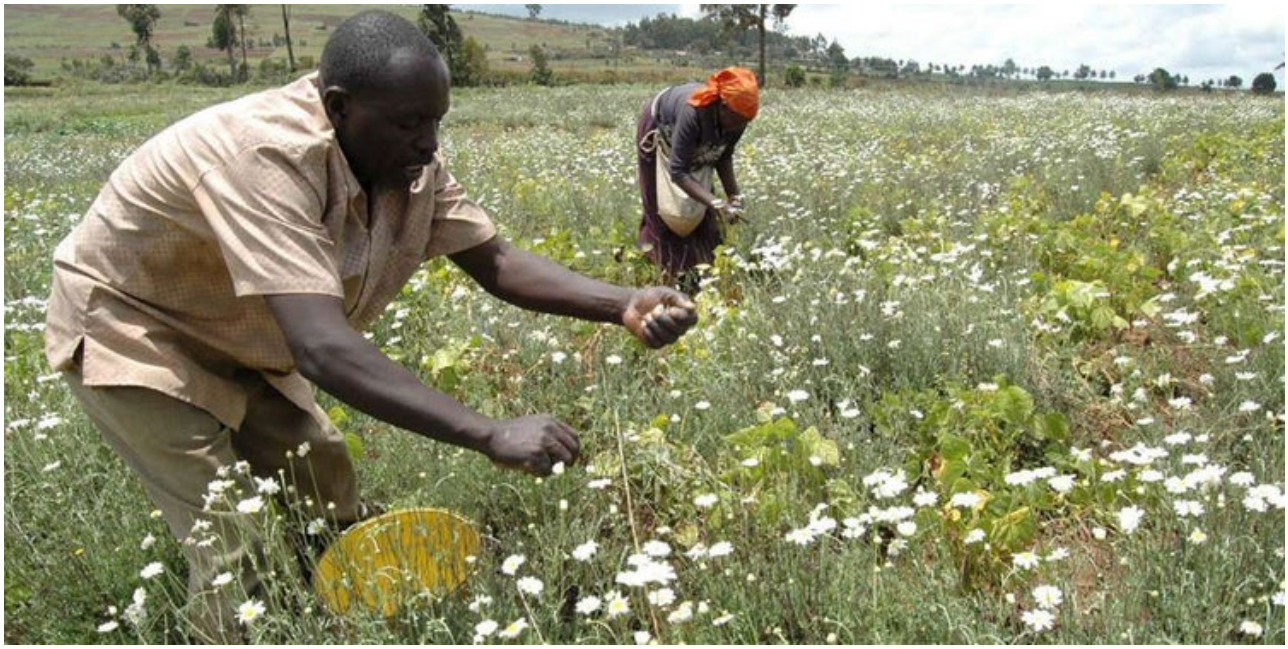

a) What is the above crop?

b) What is the physical requirement for the growth of this crop?

c) In Tanzania in which regions are the main producer for the above crop?

d) What is the main use for the product above?

e) What is the scale of production of the above product? Give two reasons.